MATEMATIKA

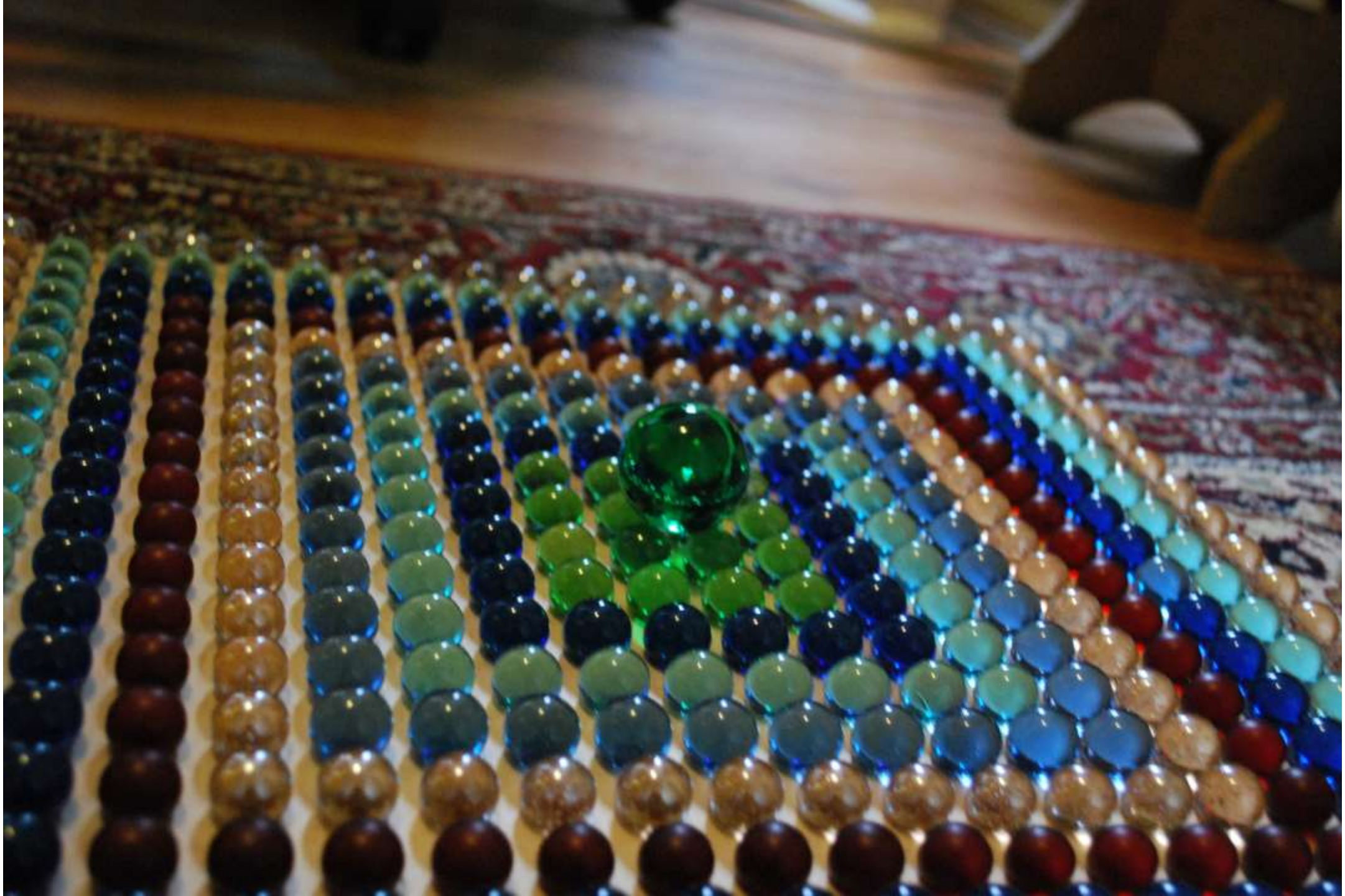

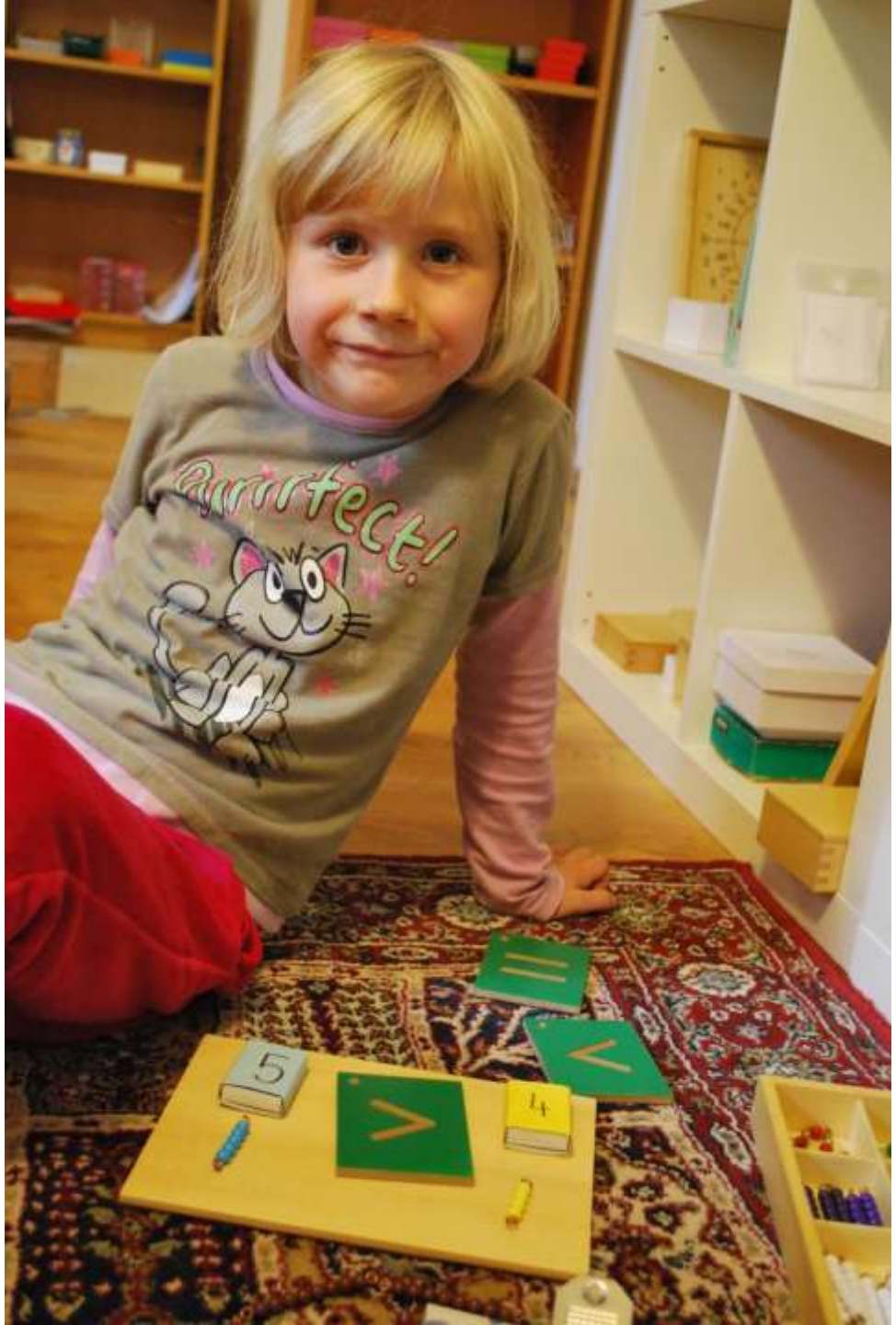
purrfect!
5
4

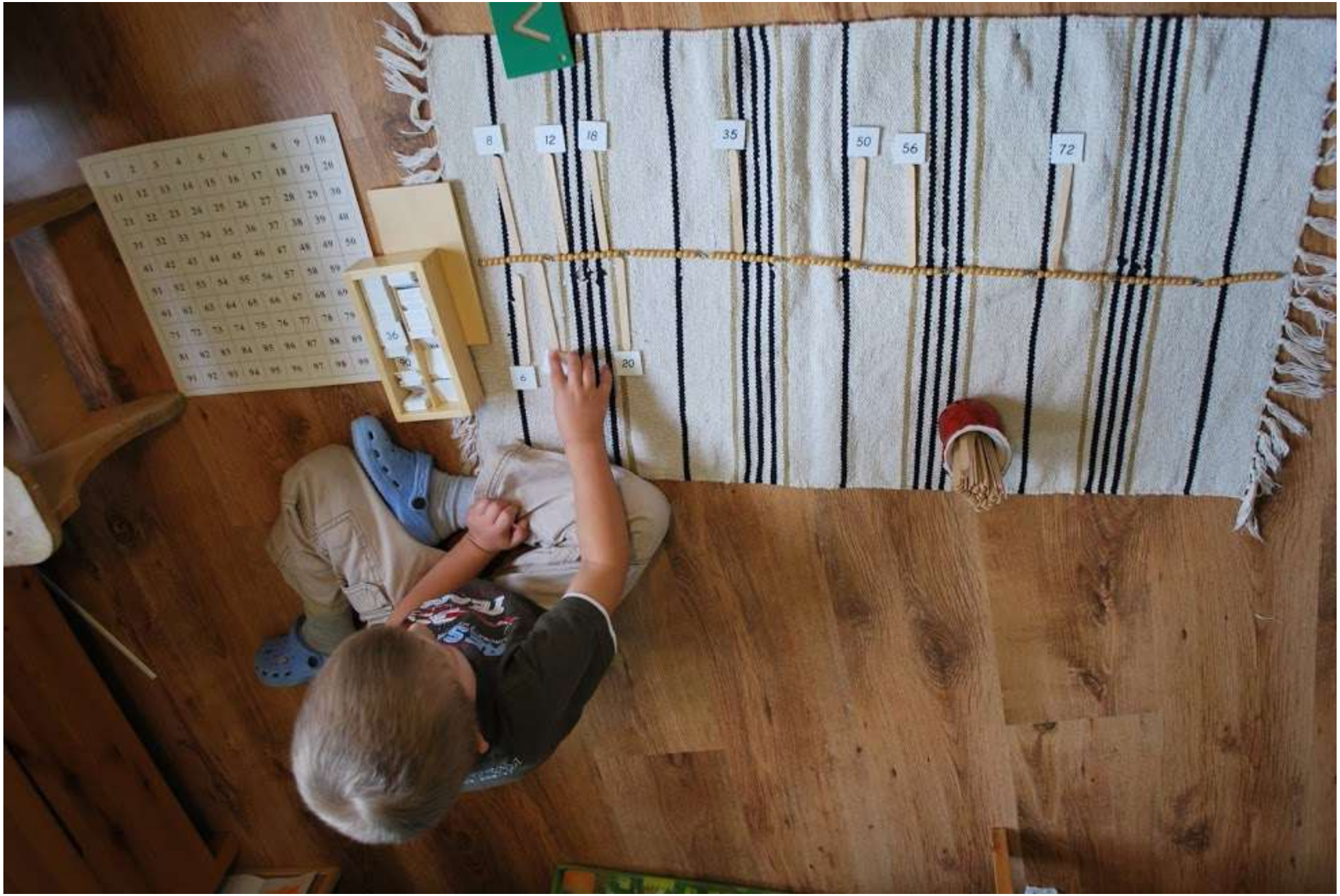
8
12
18
35
50
56
72
6
20
36
90

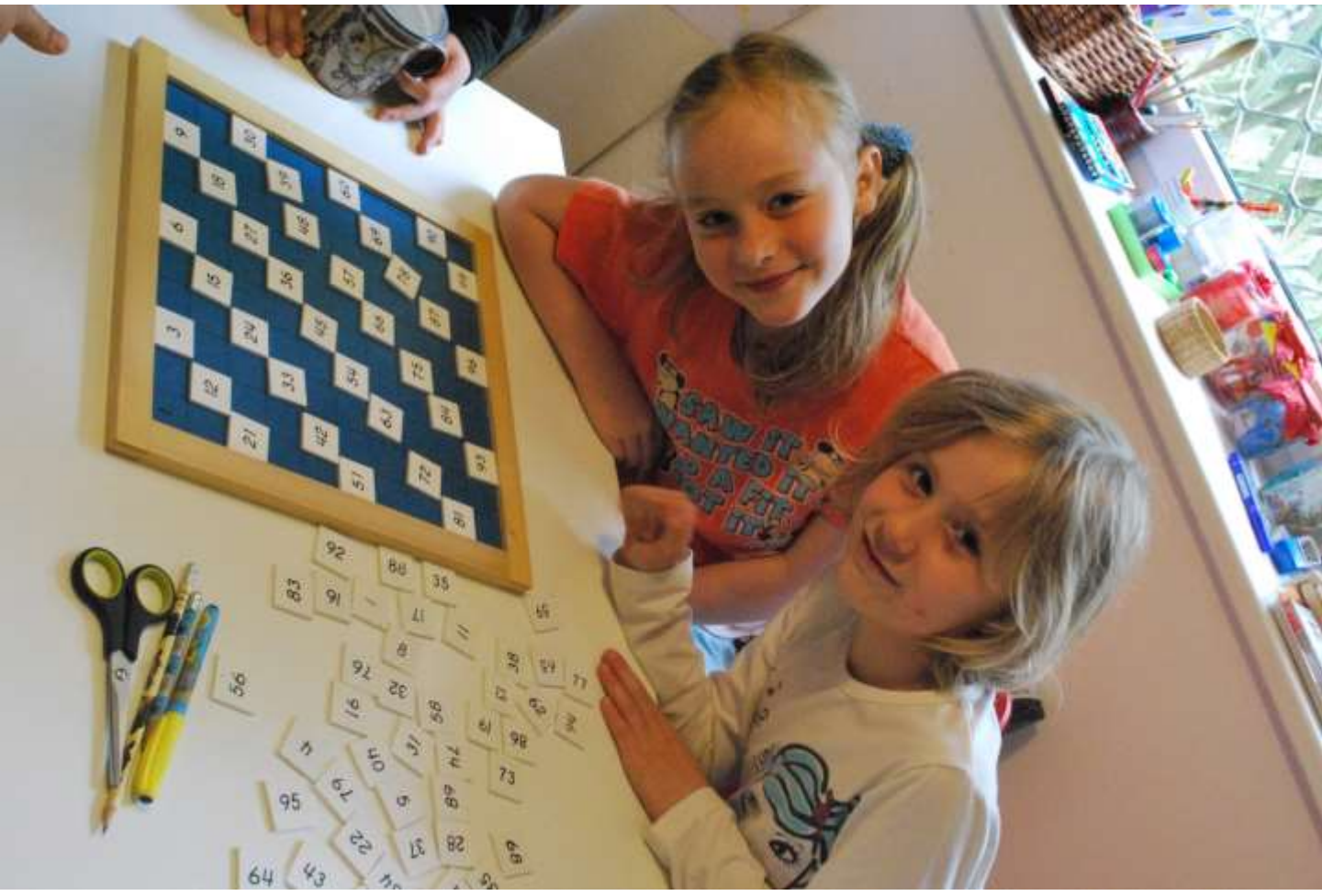

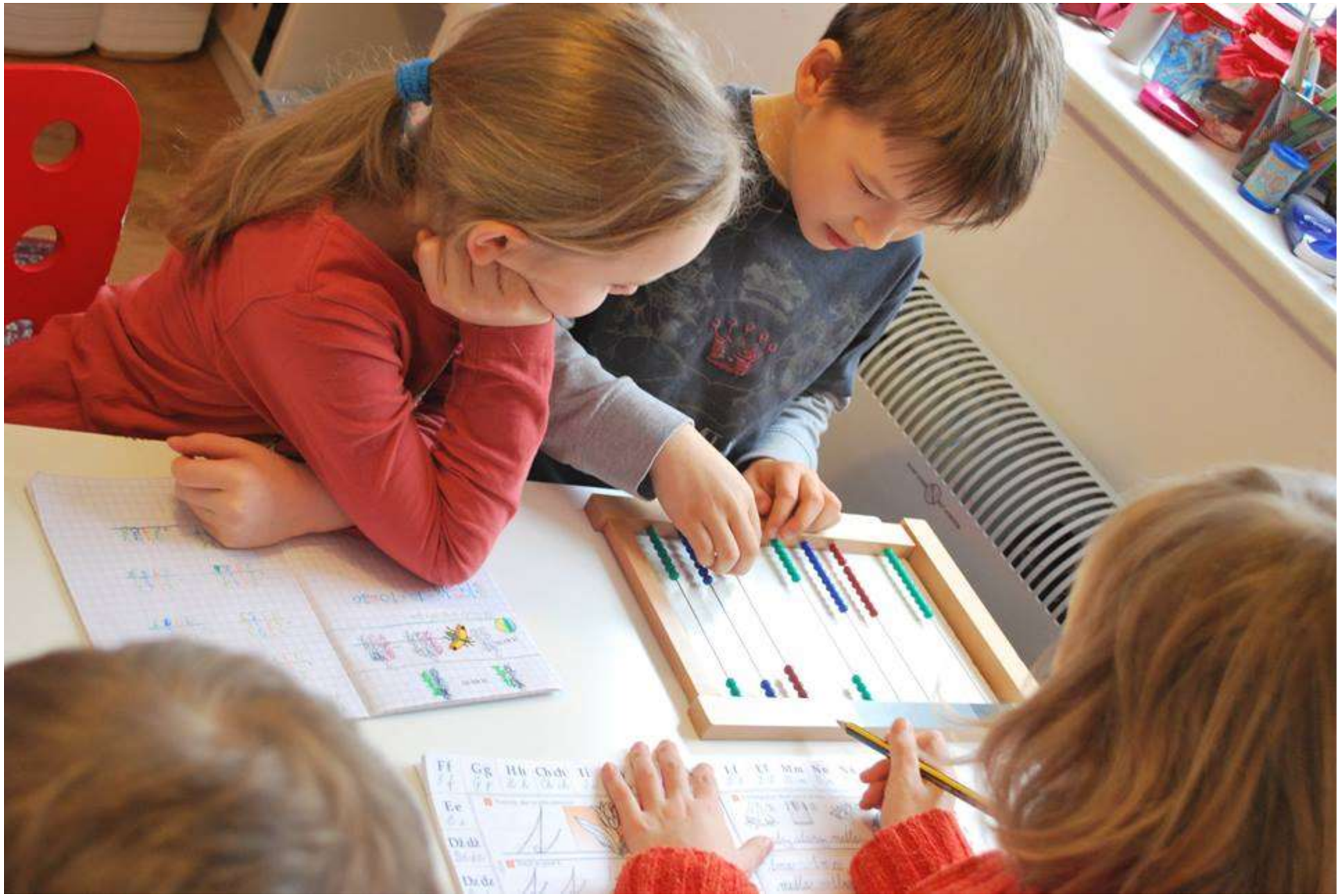

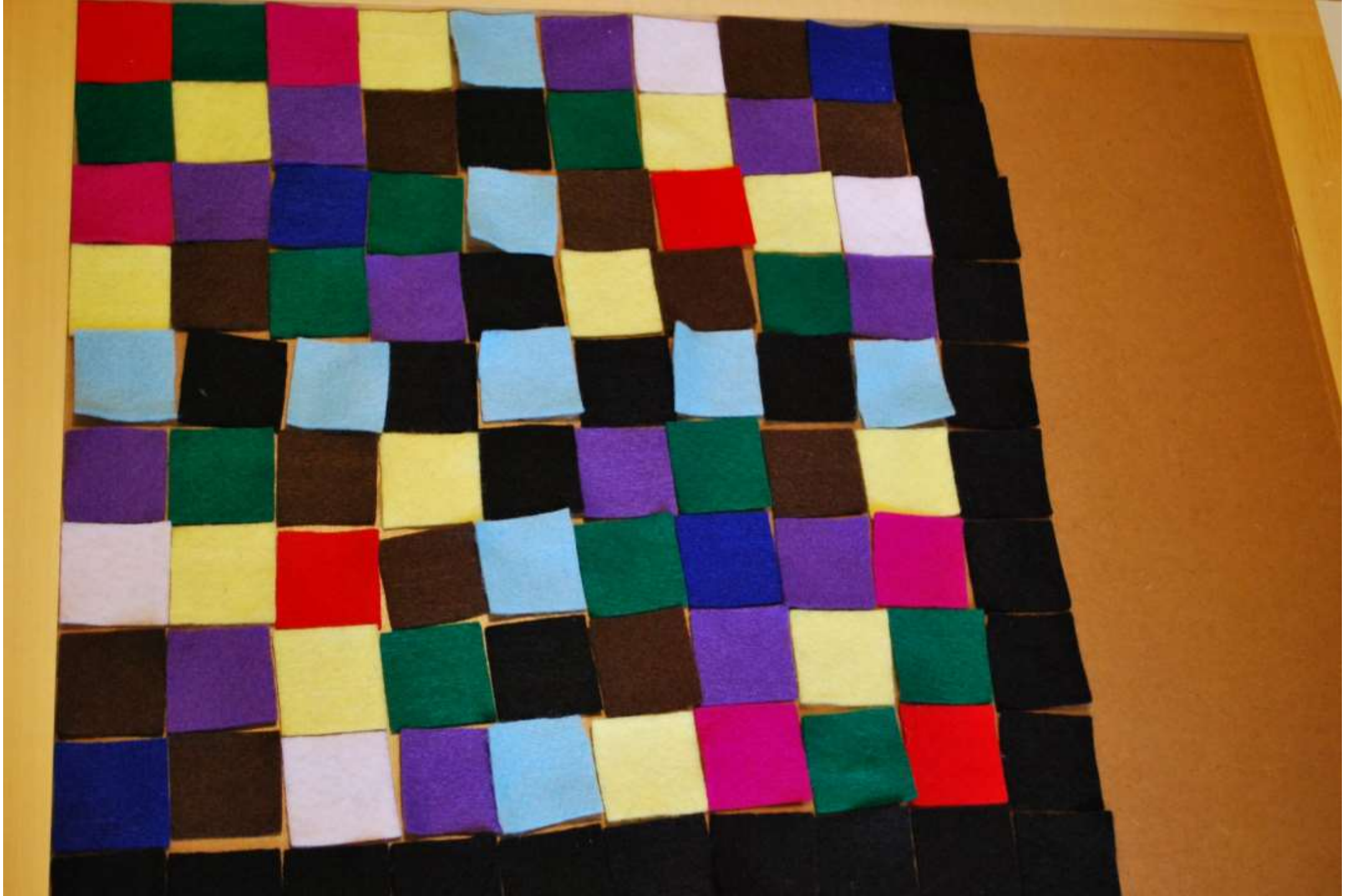

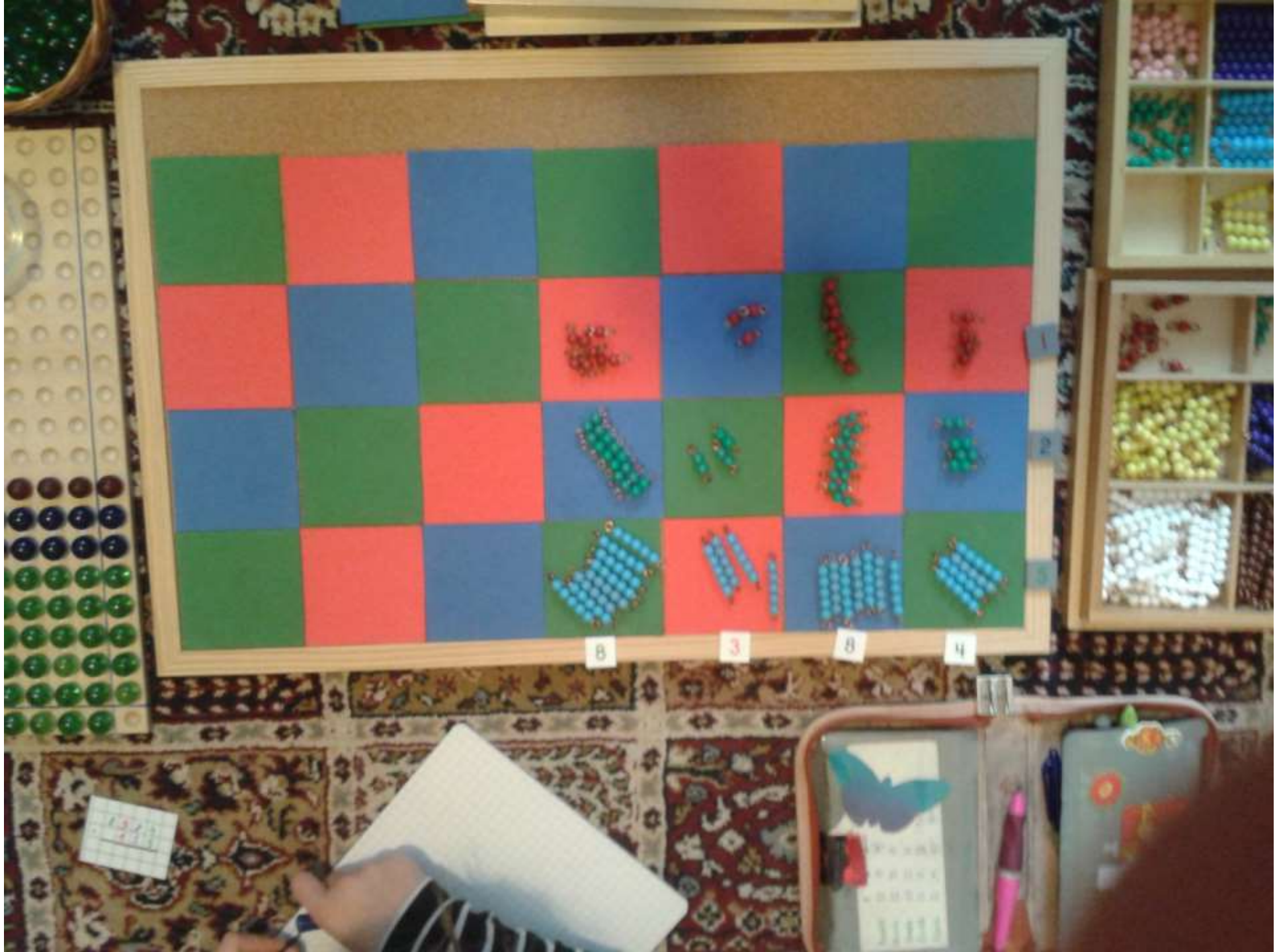
1
2
3
8
3
8
4

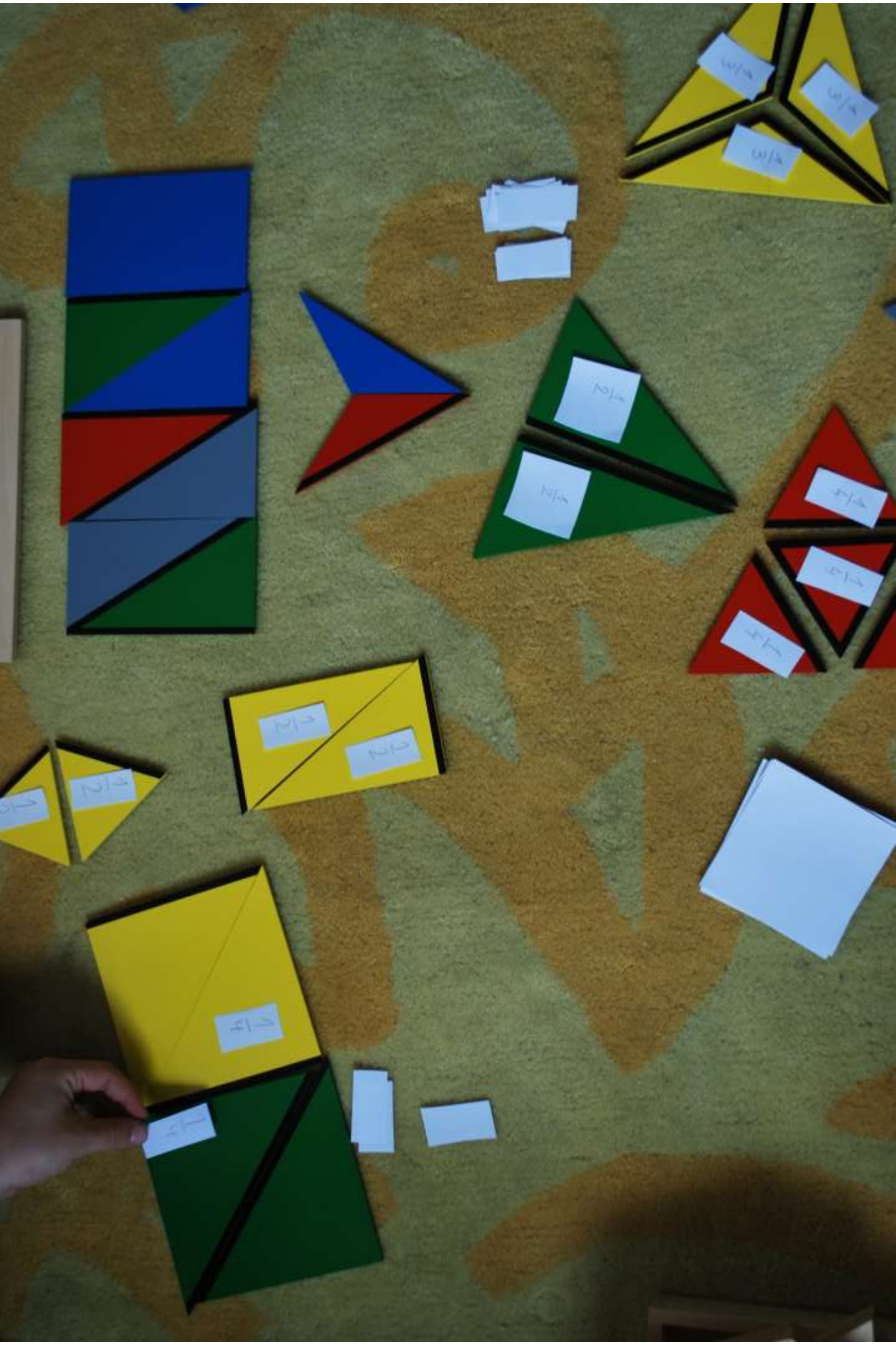

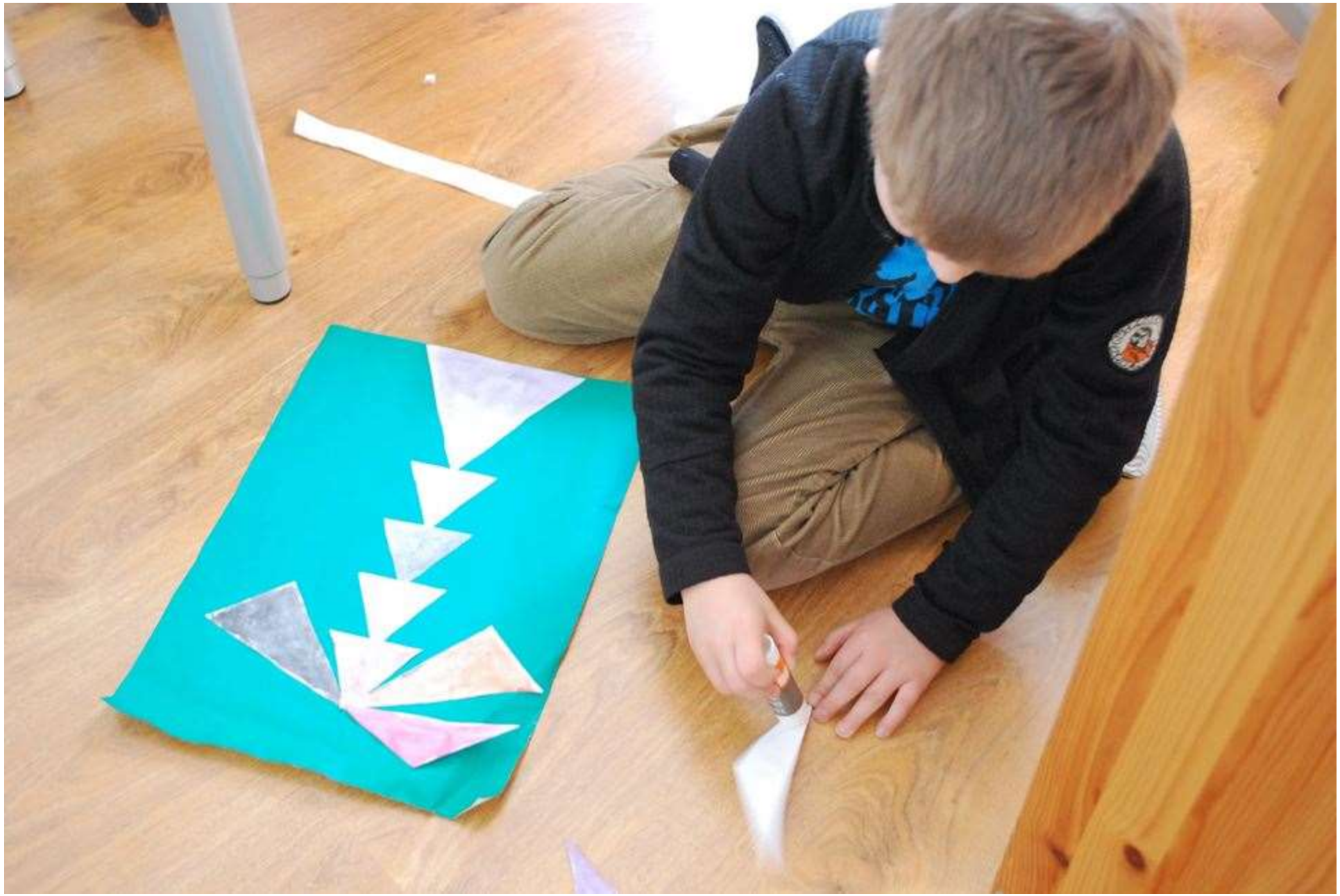

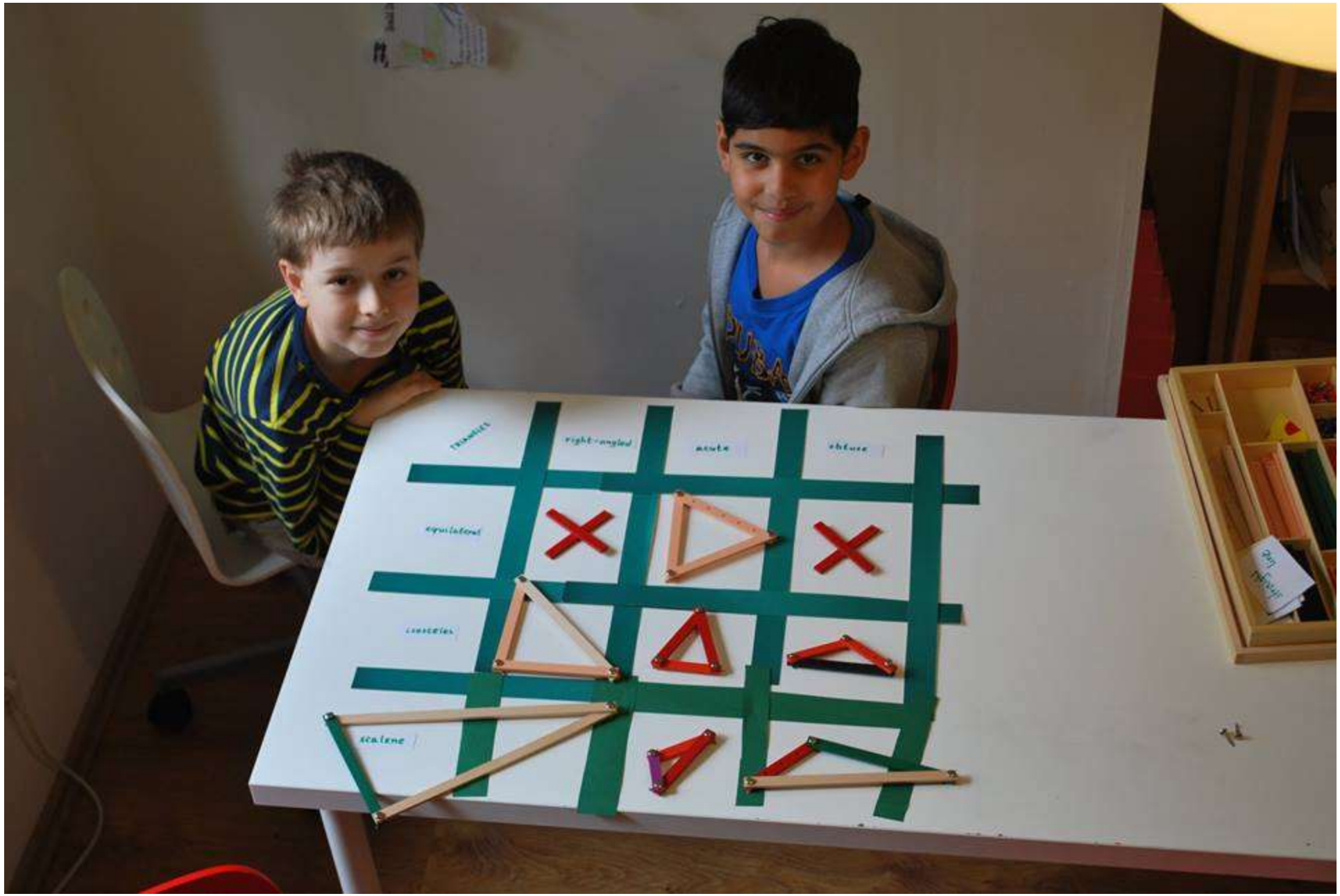

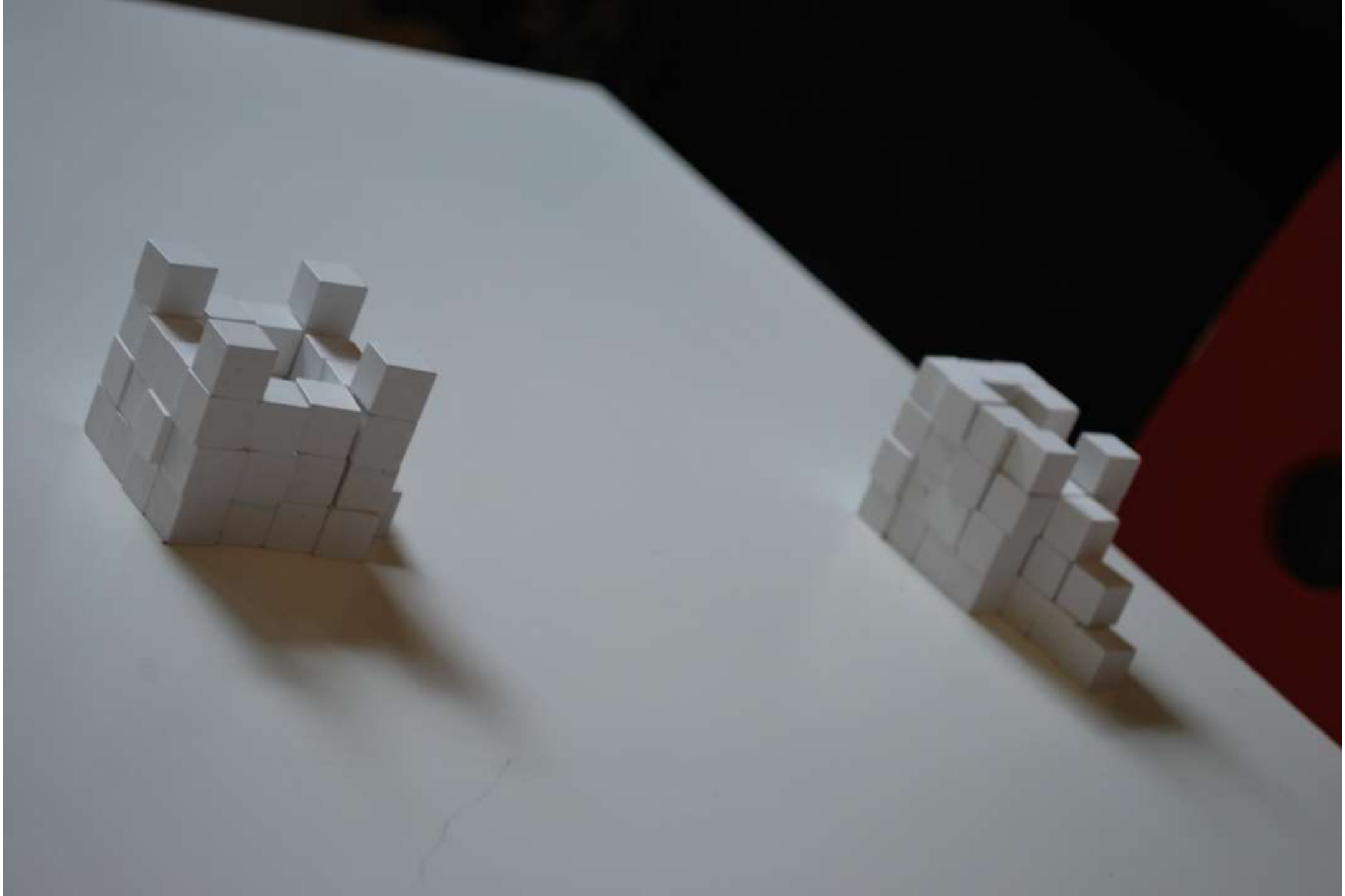

right-angled
acute
obtuse
equilateral
isosceles
scalene

JAZYK

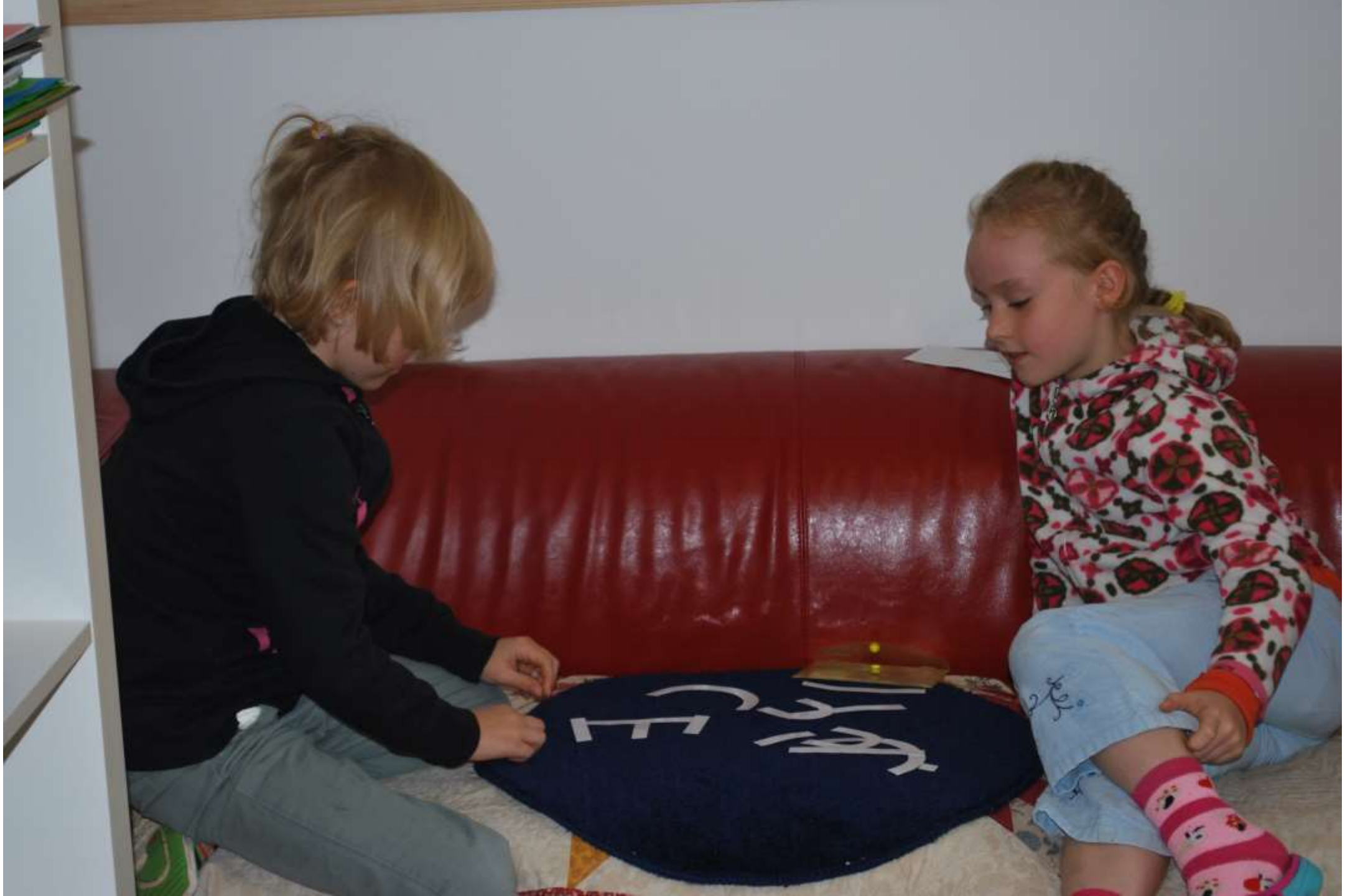

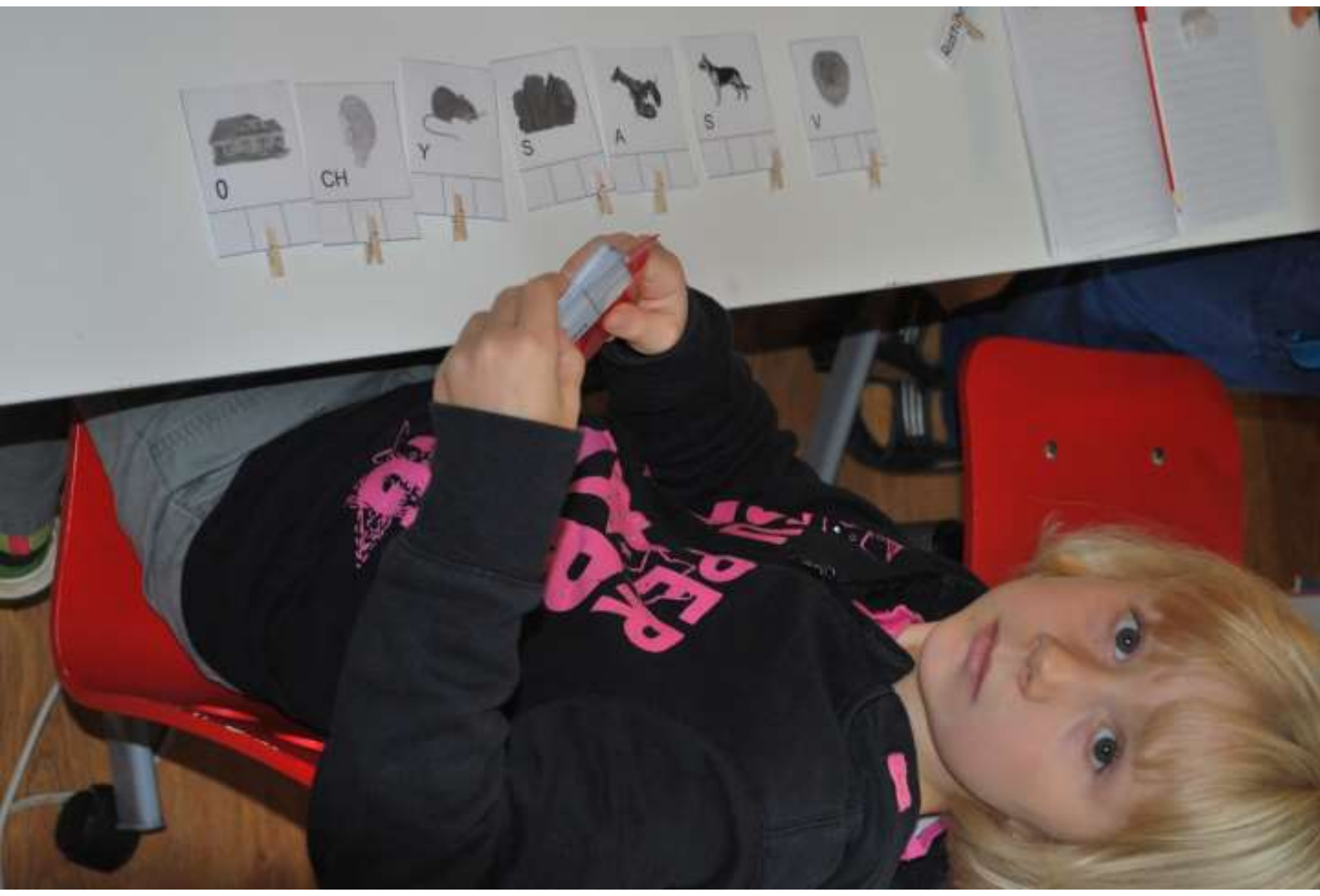

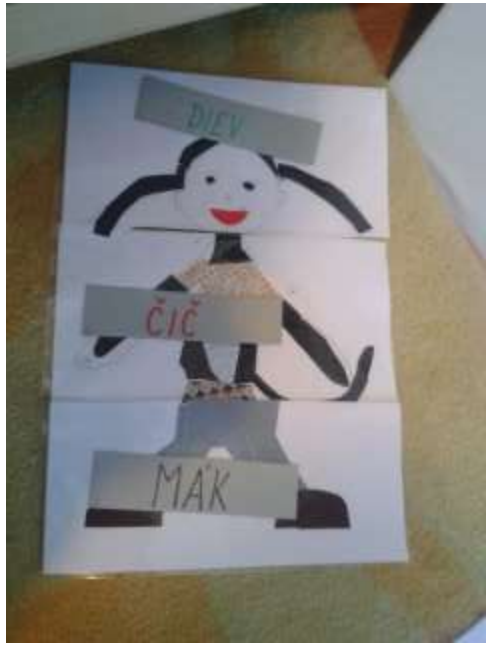

O
CH
Y
S
A
S
N

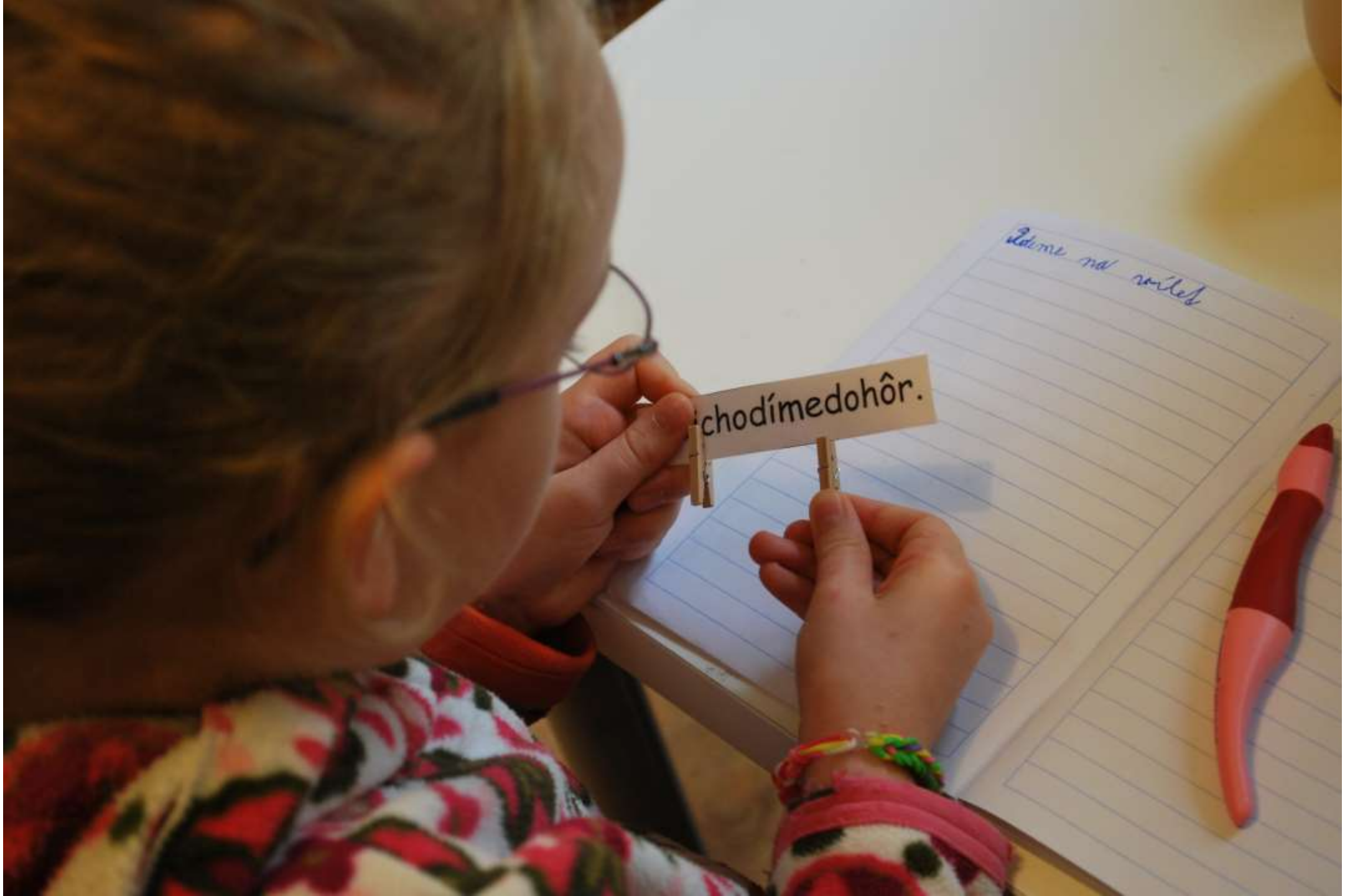

DIEV
ČIČ
MAK

chodímedohôr.

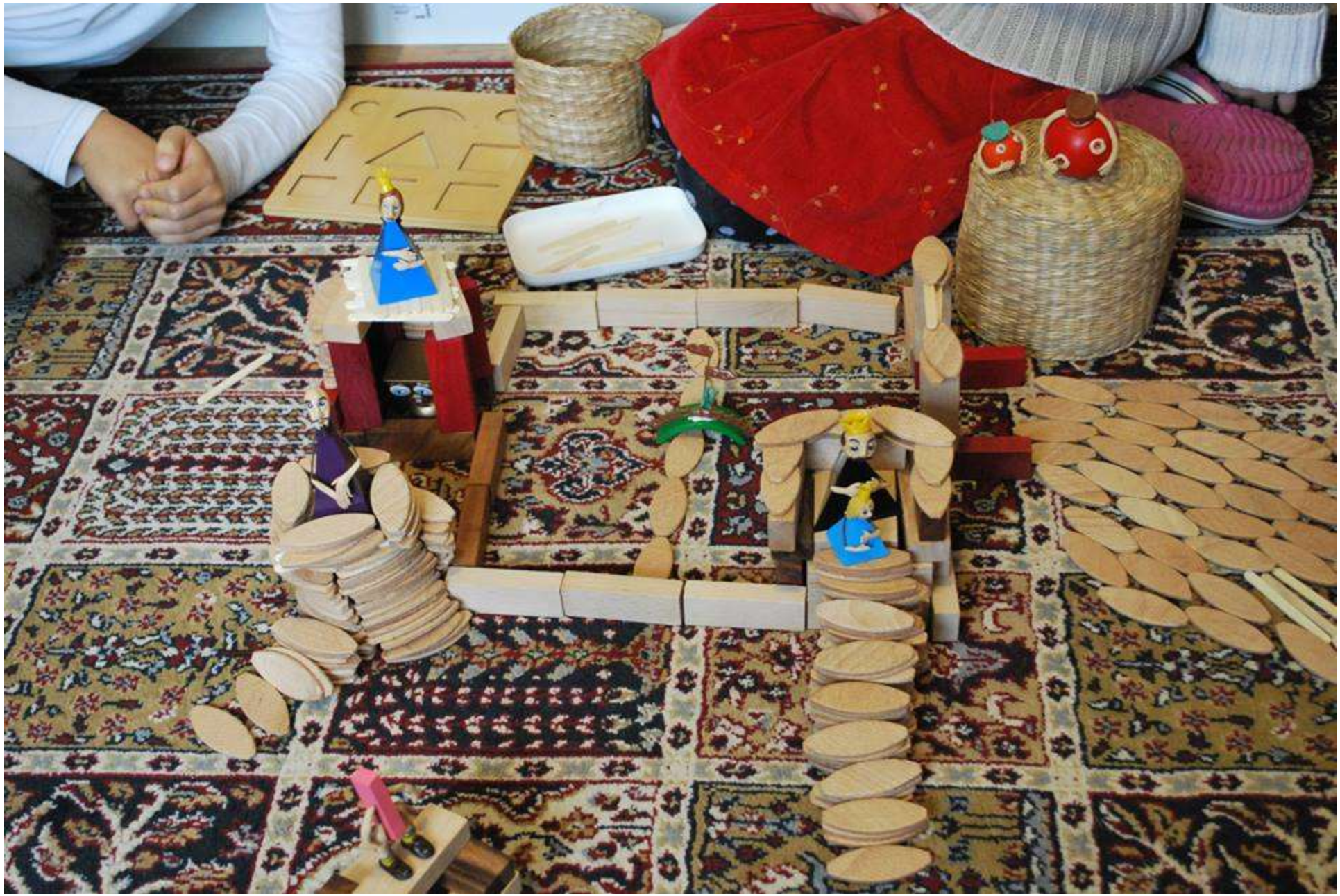

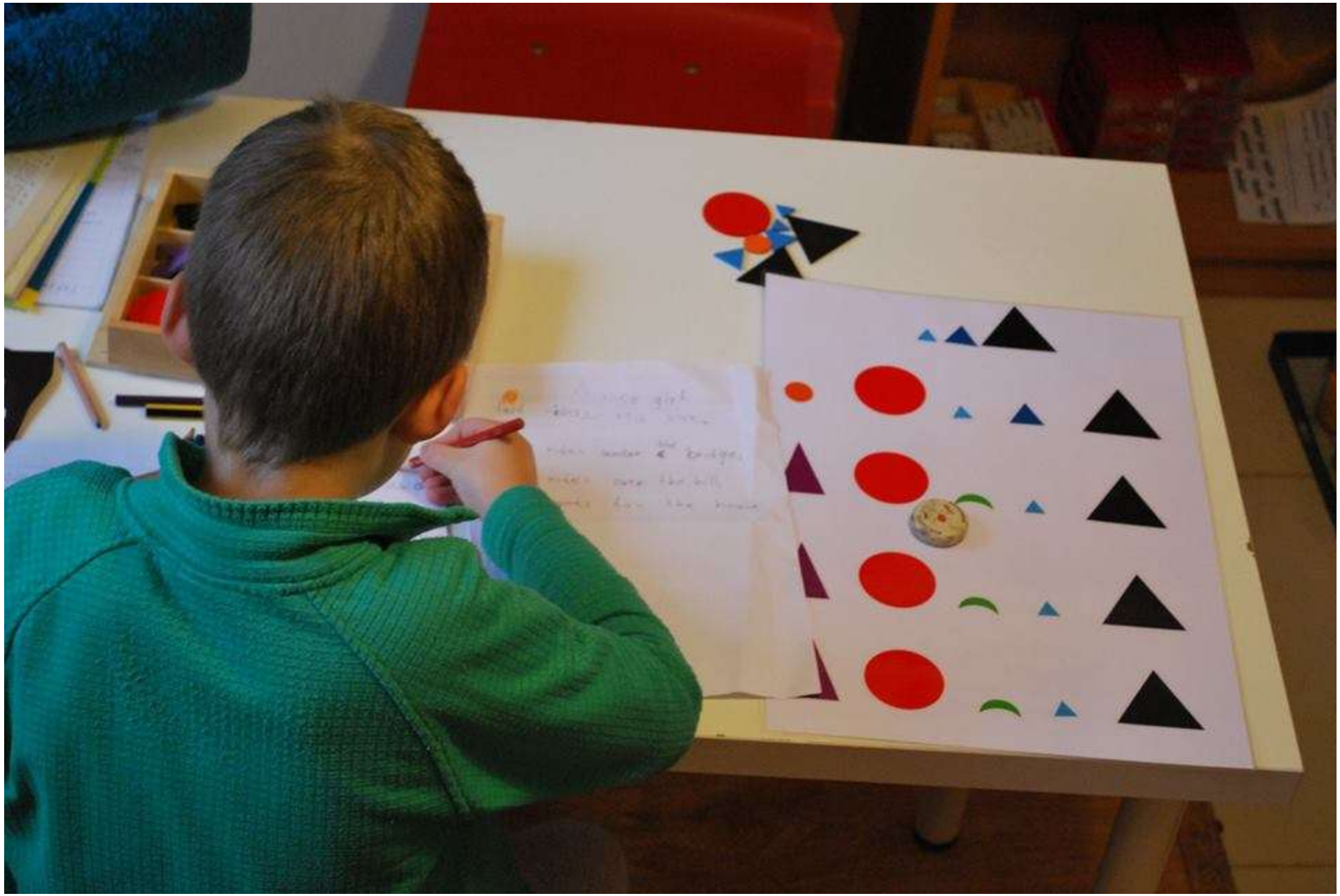

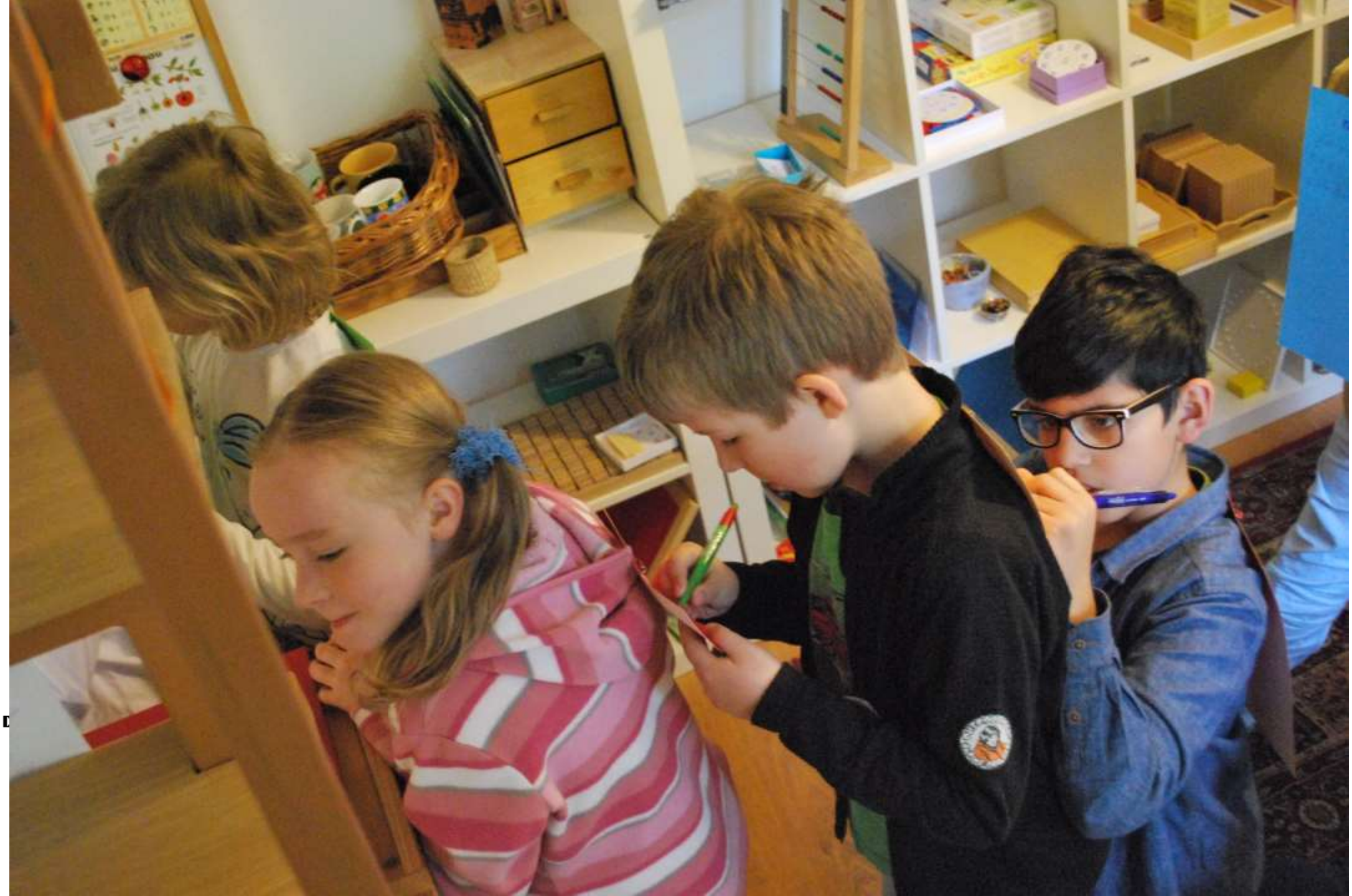

Katka sa rozhodla, že bude piecť čerešňový koláč.

Našla kuchársku knihu.

Najprv si prečítala recept a na lístok napísala, čo potrebuje.

Lístok si dala do vrecka.

Potrebné suroviny išla kúpiť do obchodu.

Kúpila všetko čo potrebovala.

Keď sa vrátila, vytiahla váhu a navážila si múku a maslo.

Umyla si ruky.

KOZMICKÁ VÝCHOVA

VEDY

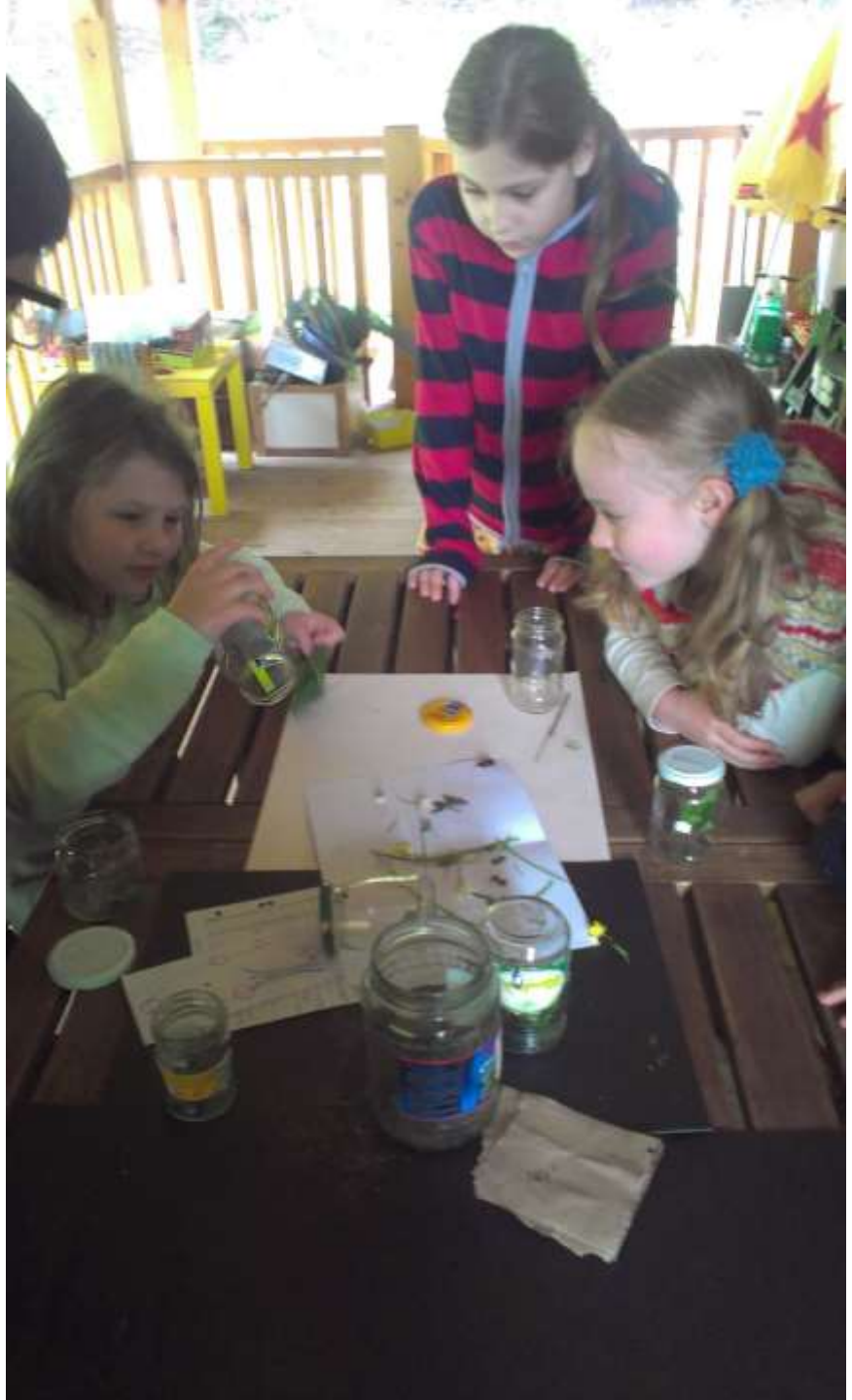

ROK

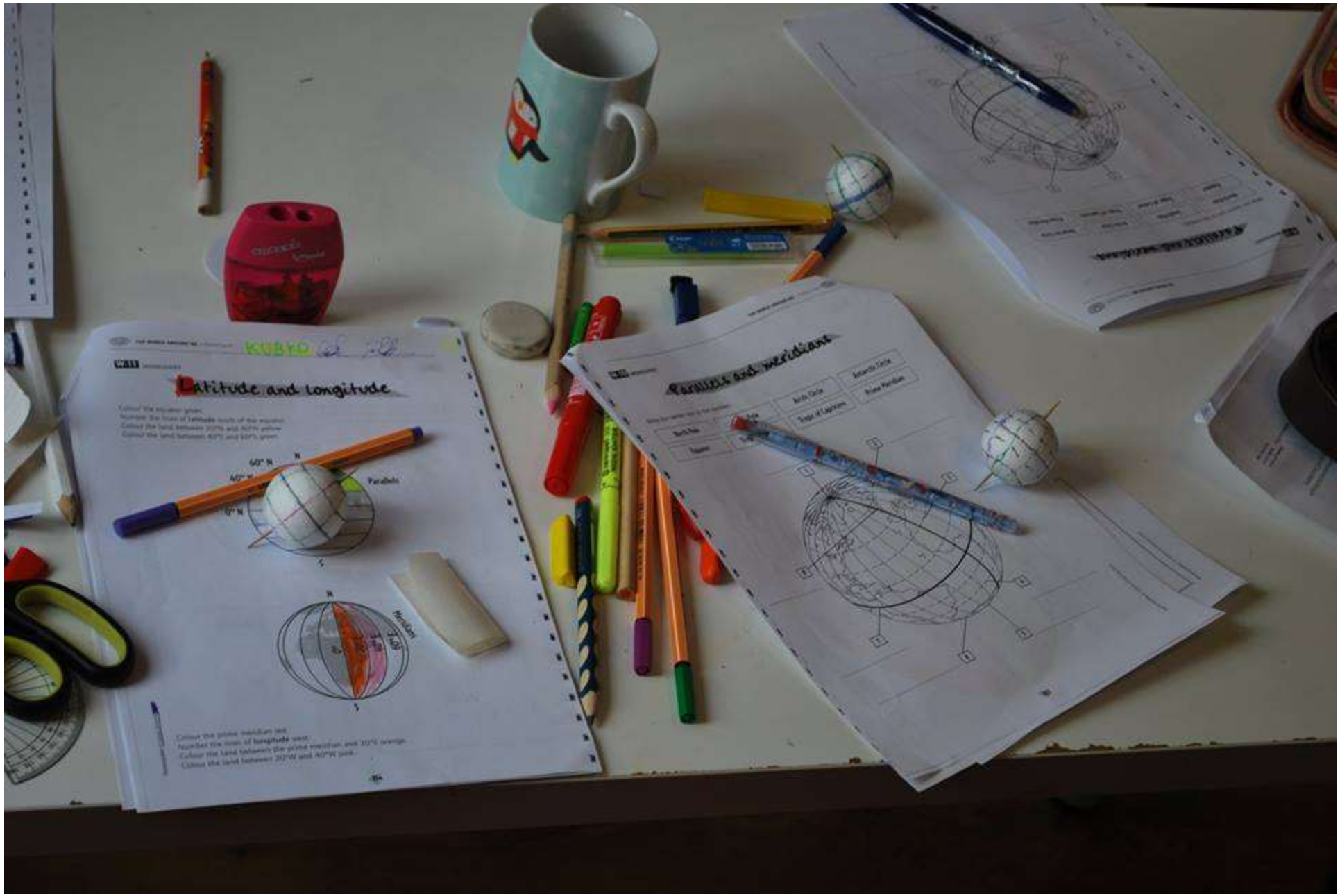

JAR
GRONT
VINTER
WINTER
HÖST
AUTUMN
SOMMAR
SUMMER
November
november
October
oktober
September
september

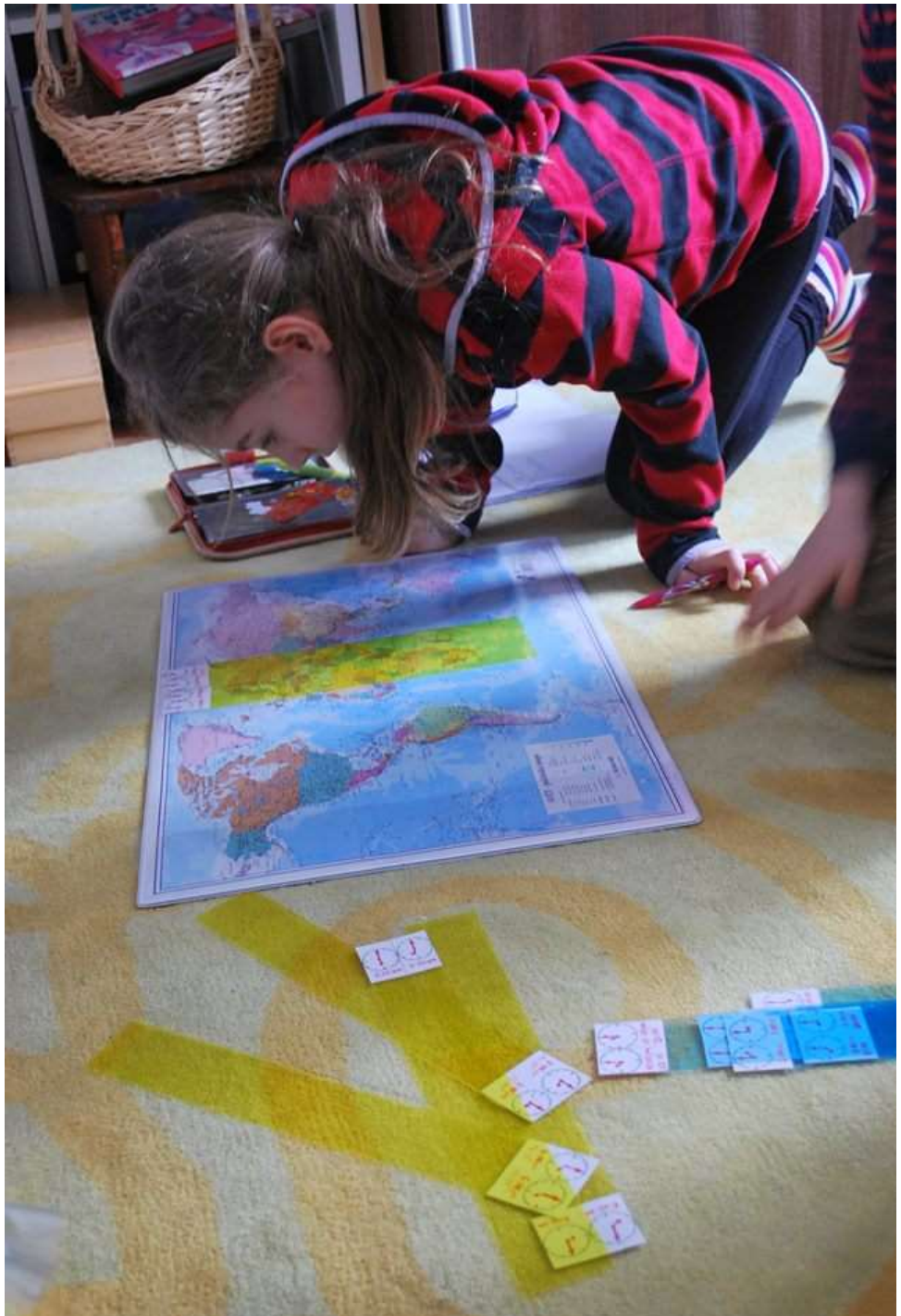

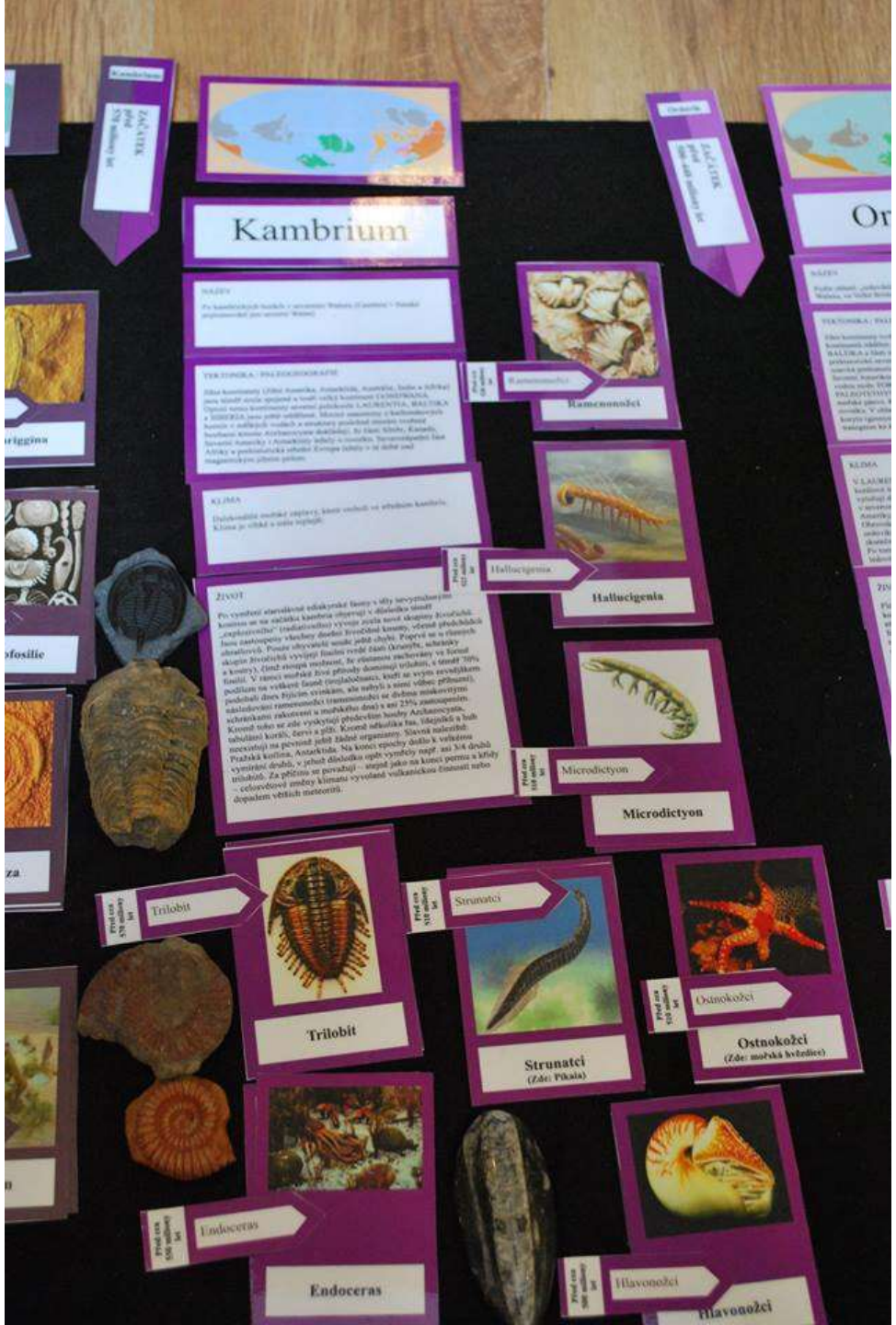

Latitude and longitude
Parallels
Meridians
Parallels and meridians

Kambrium
Ramenonožci
Hallucigenia
Microdictyon
Trilobit
Strunatci
(Zde: Pikaia)
Ostnokožci
(Zde: mořská hvězdice)
Endoceras
Hlavonožci

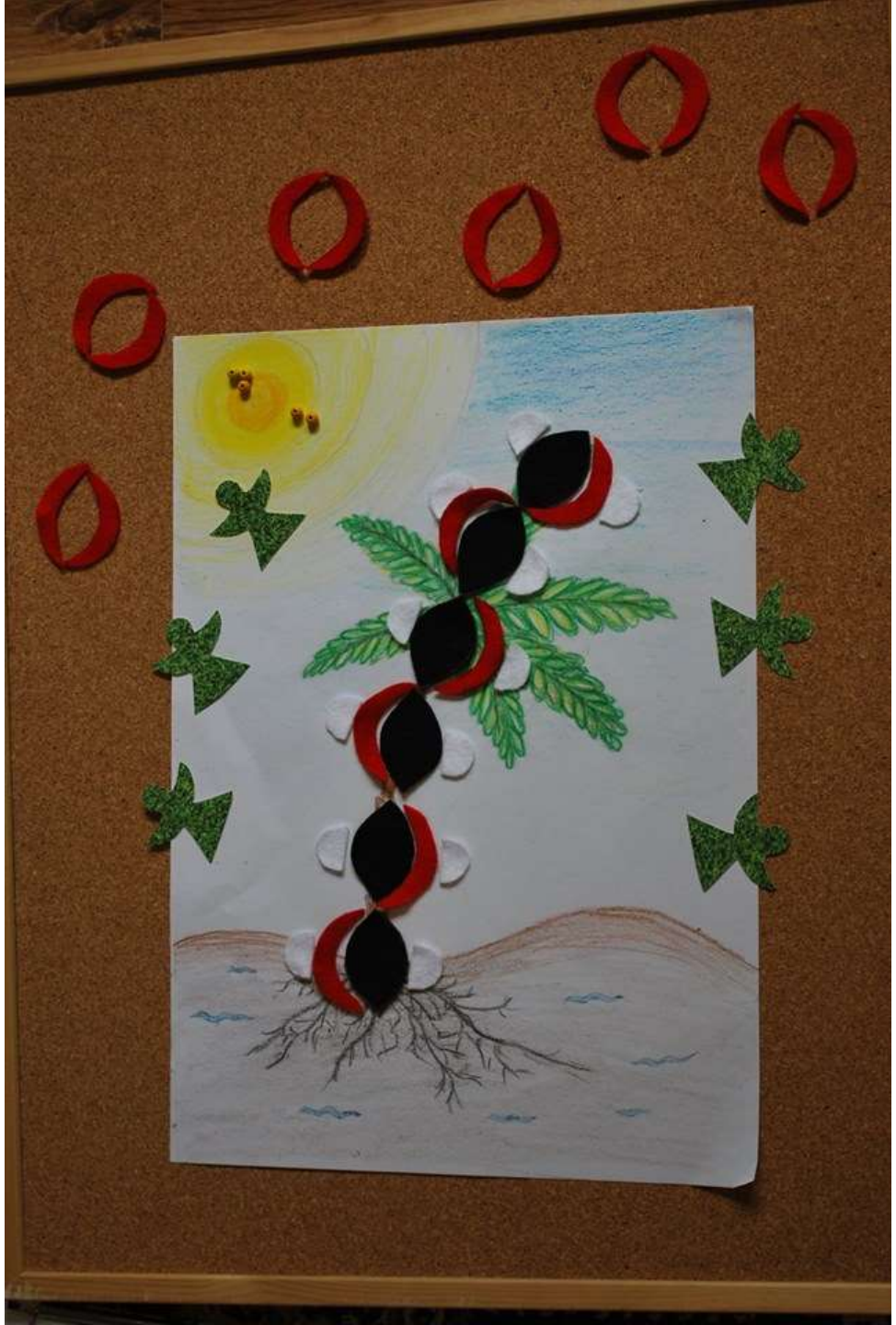

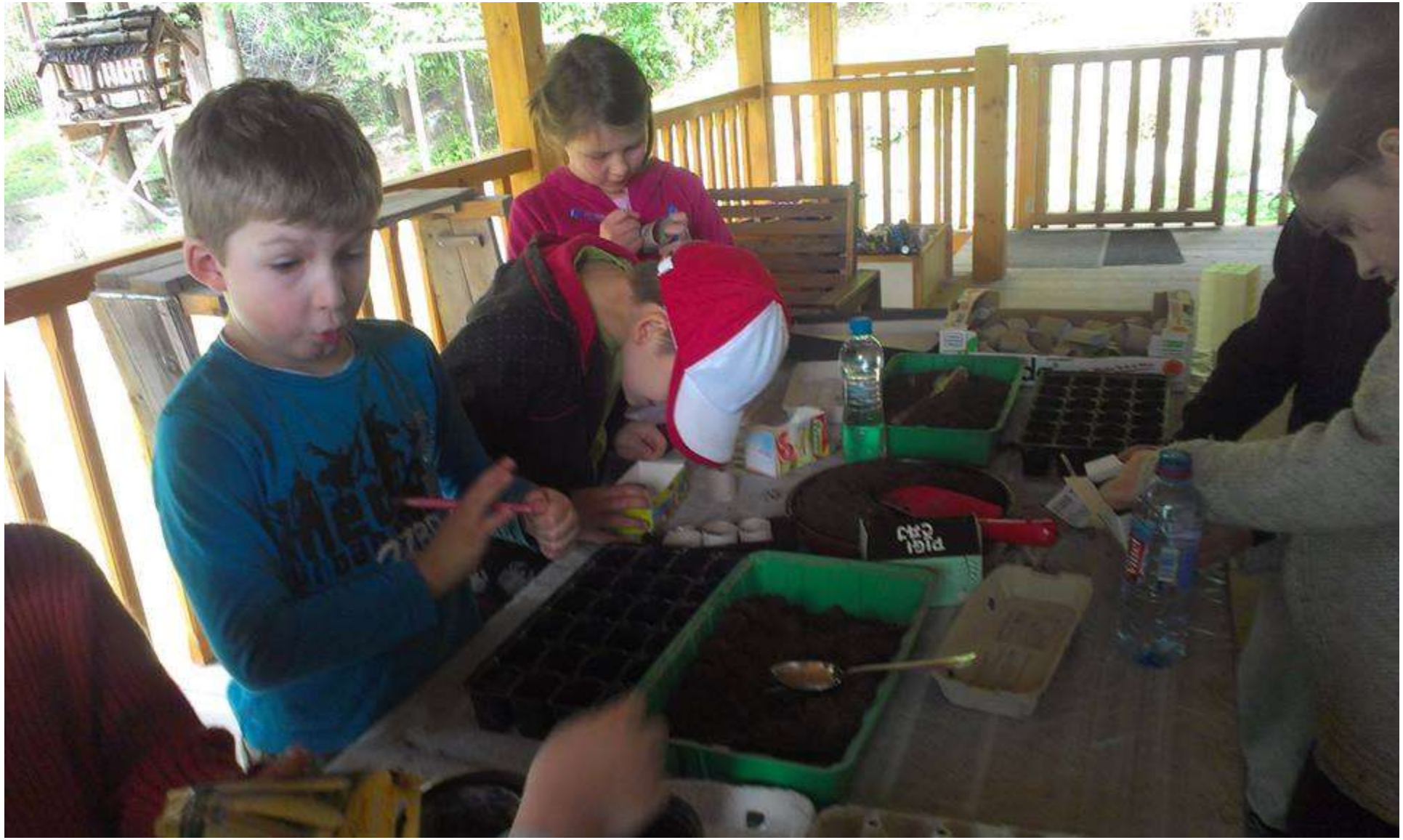

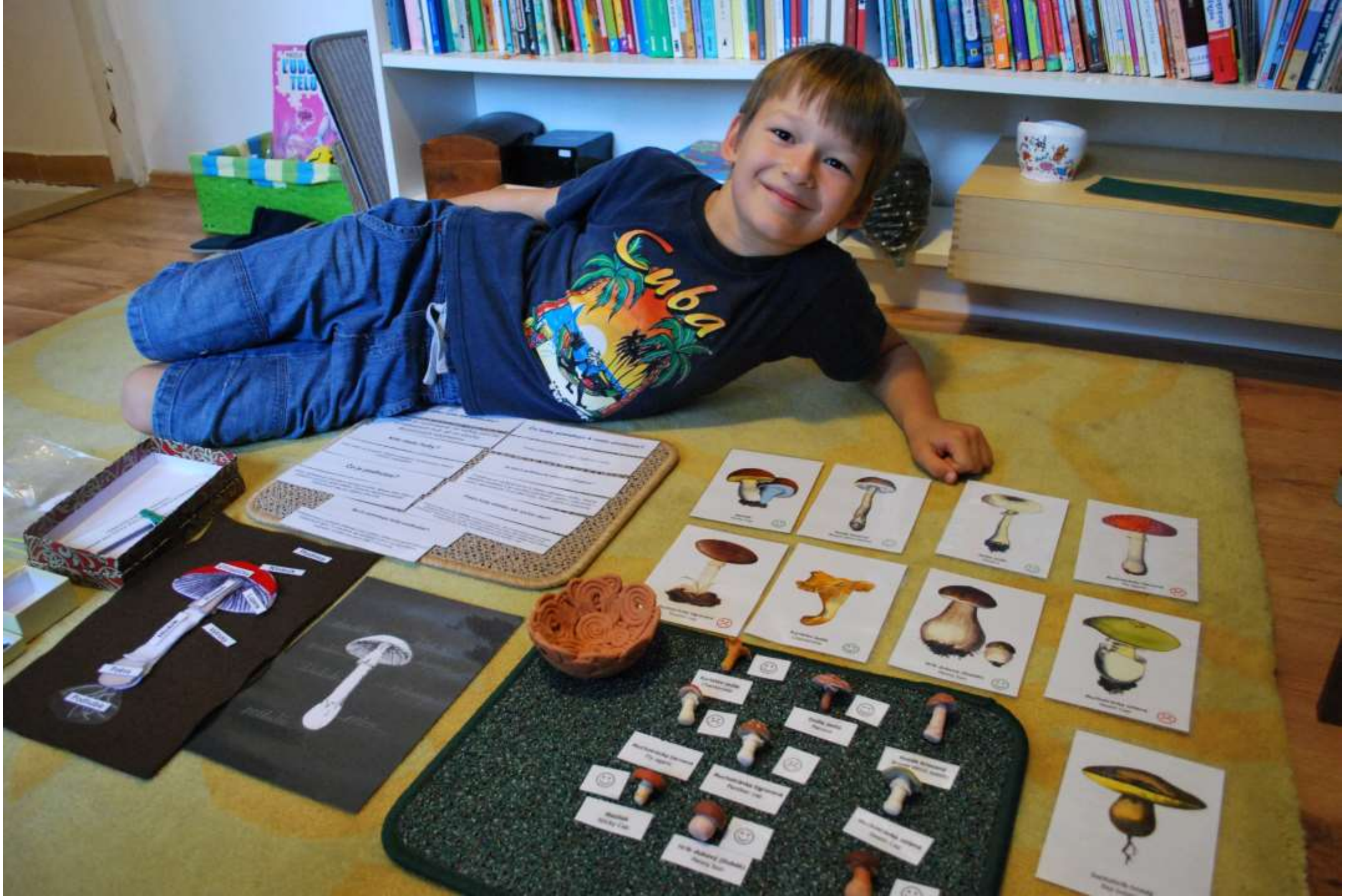
Куба

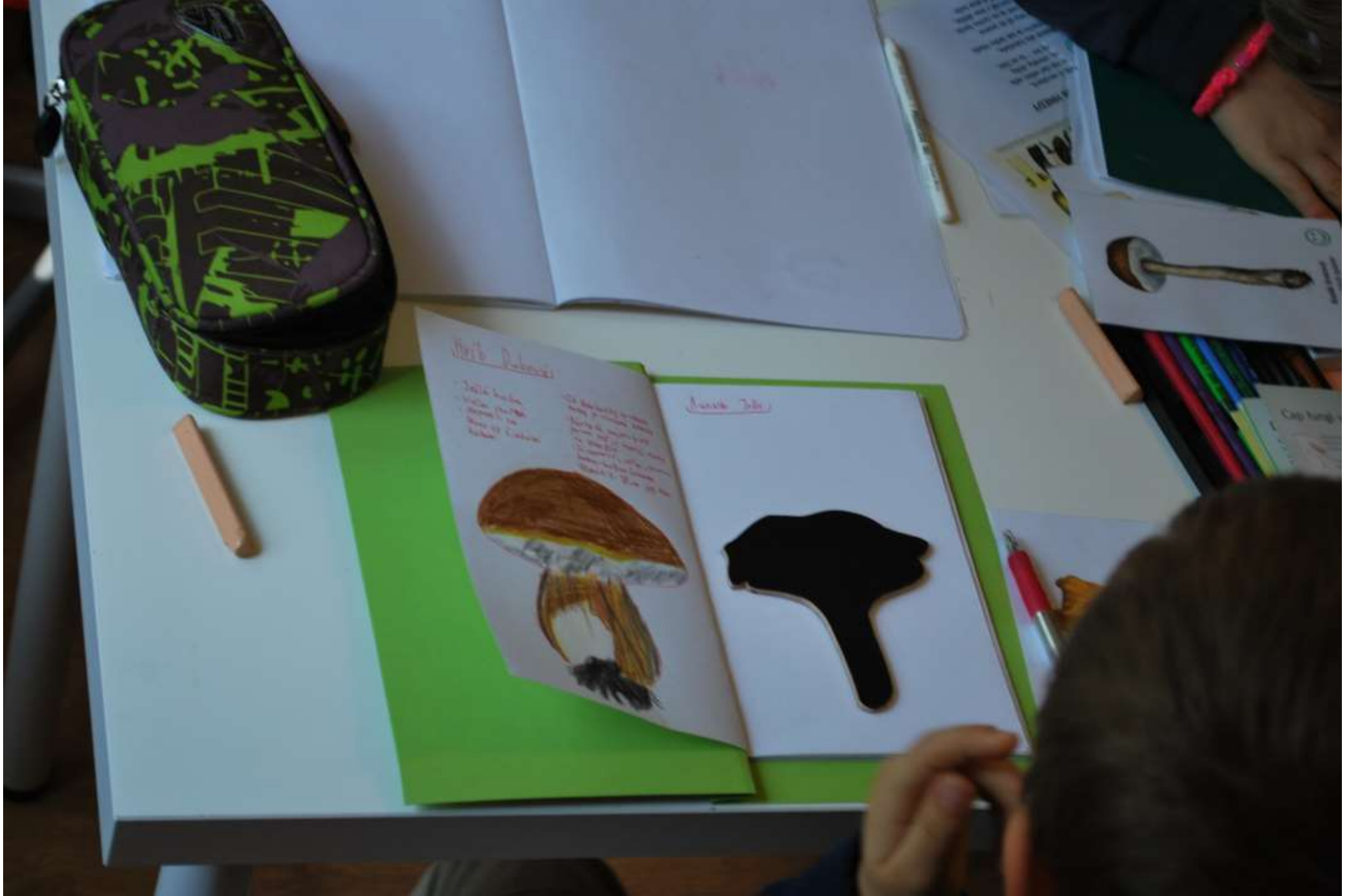

RÍŠA ZVIERAT

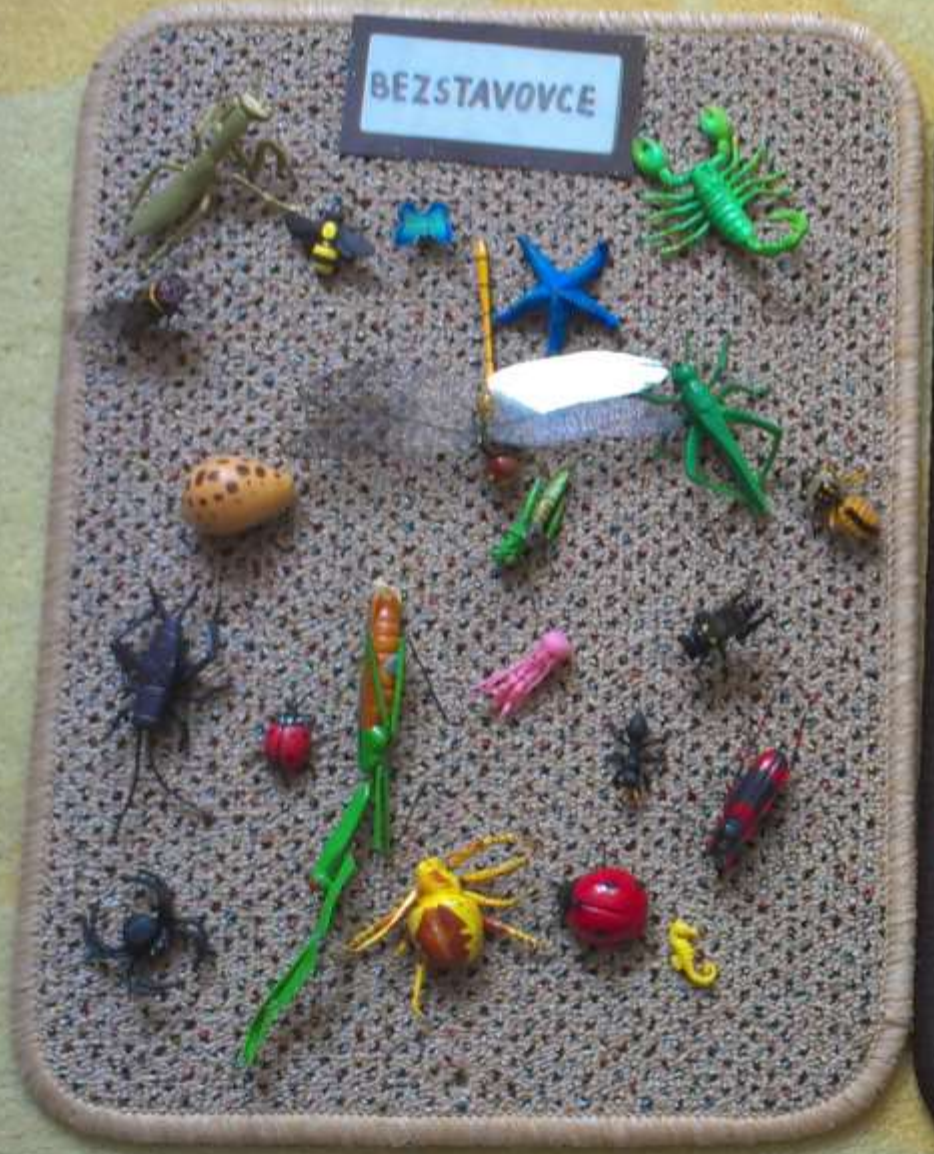

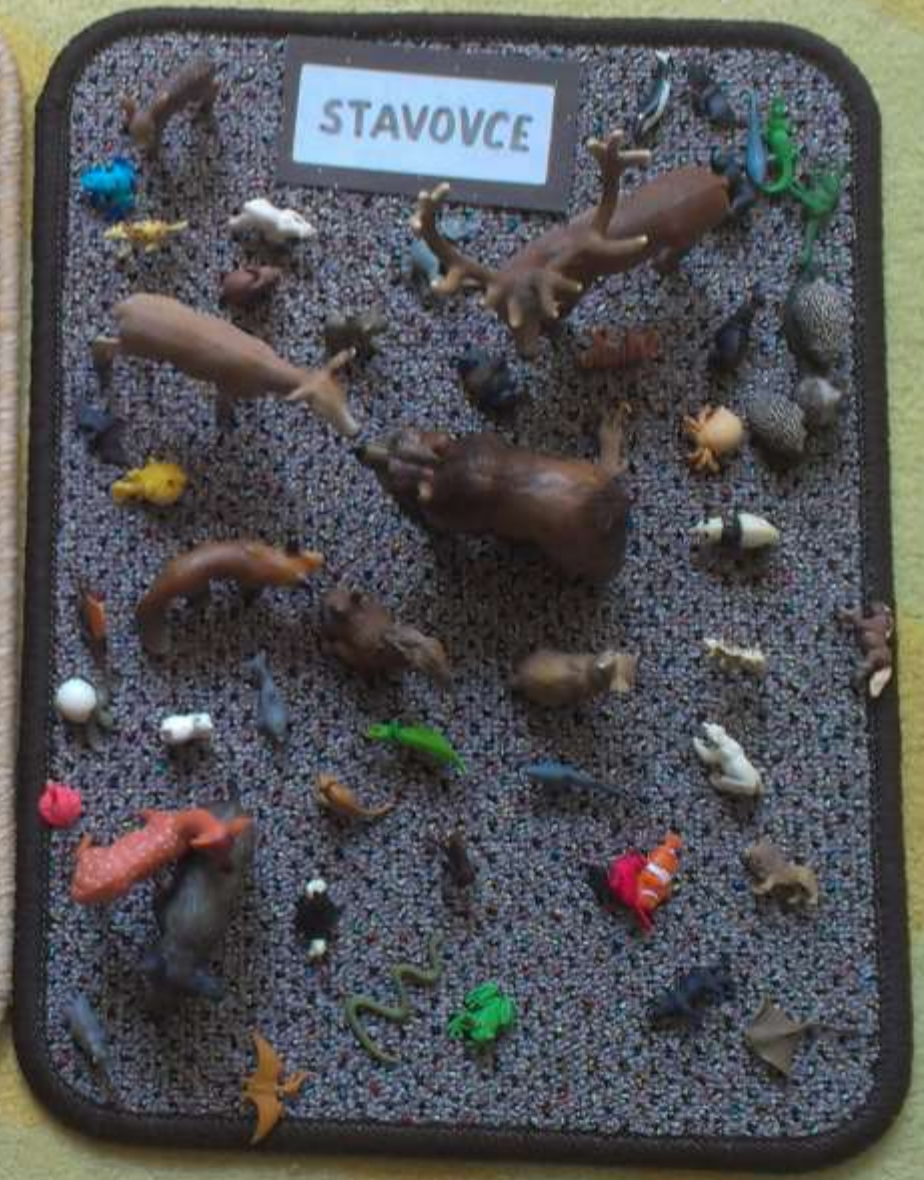

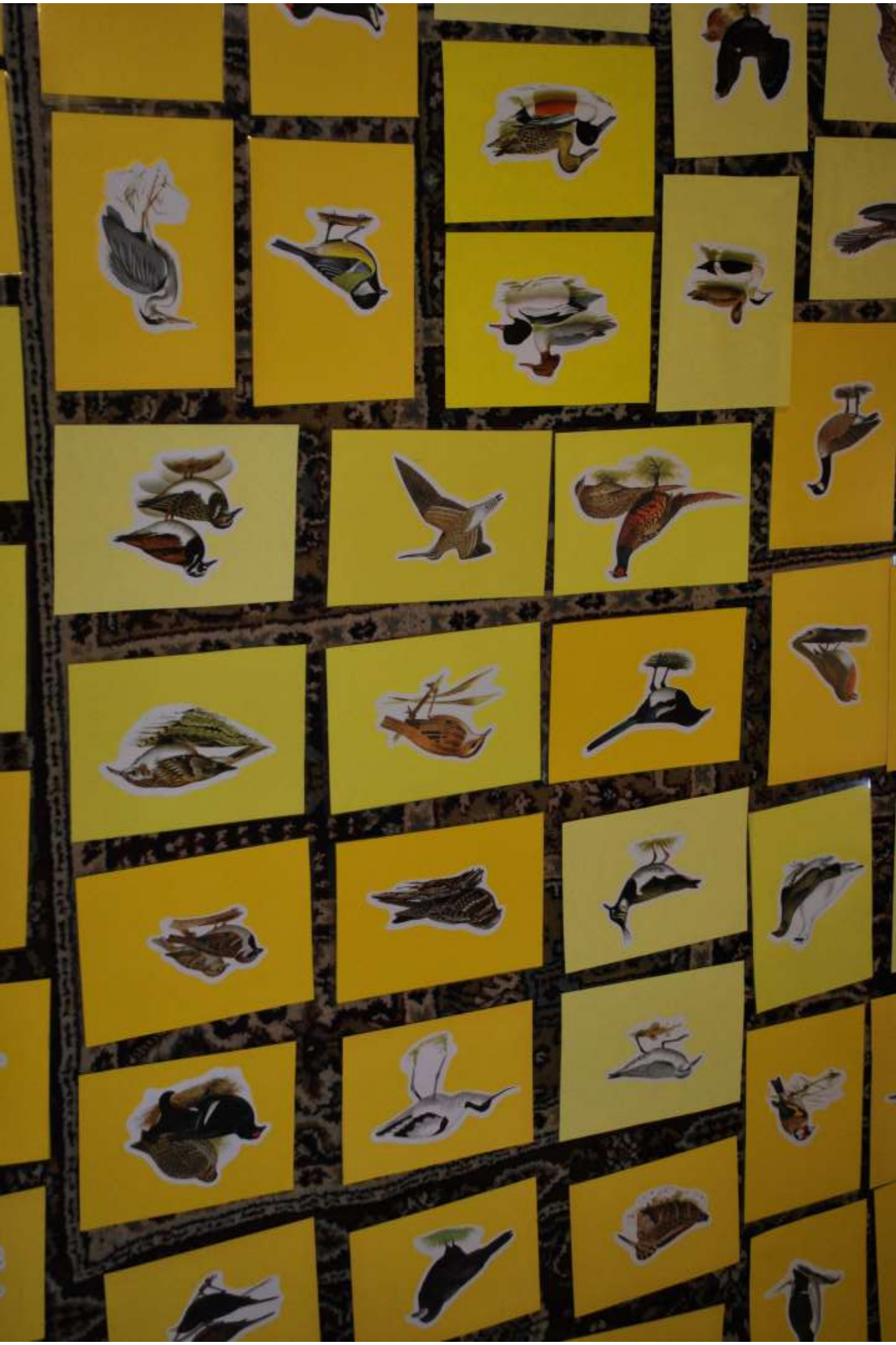

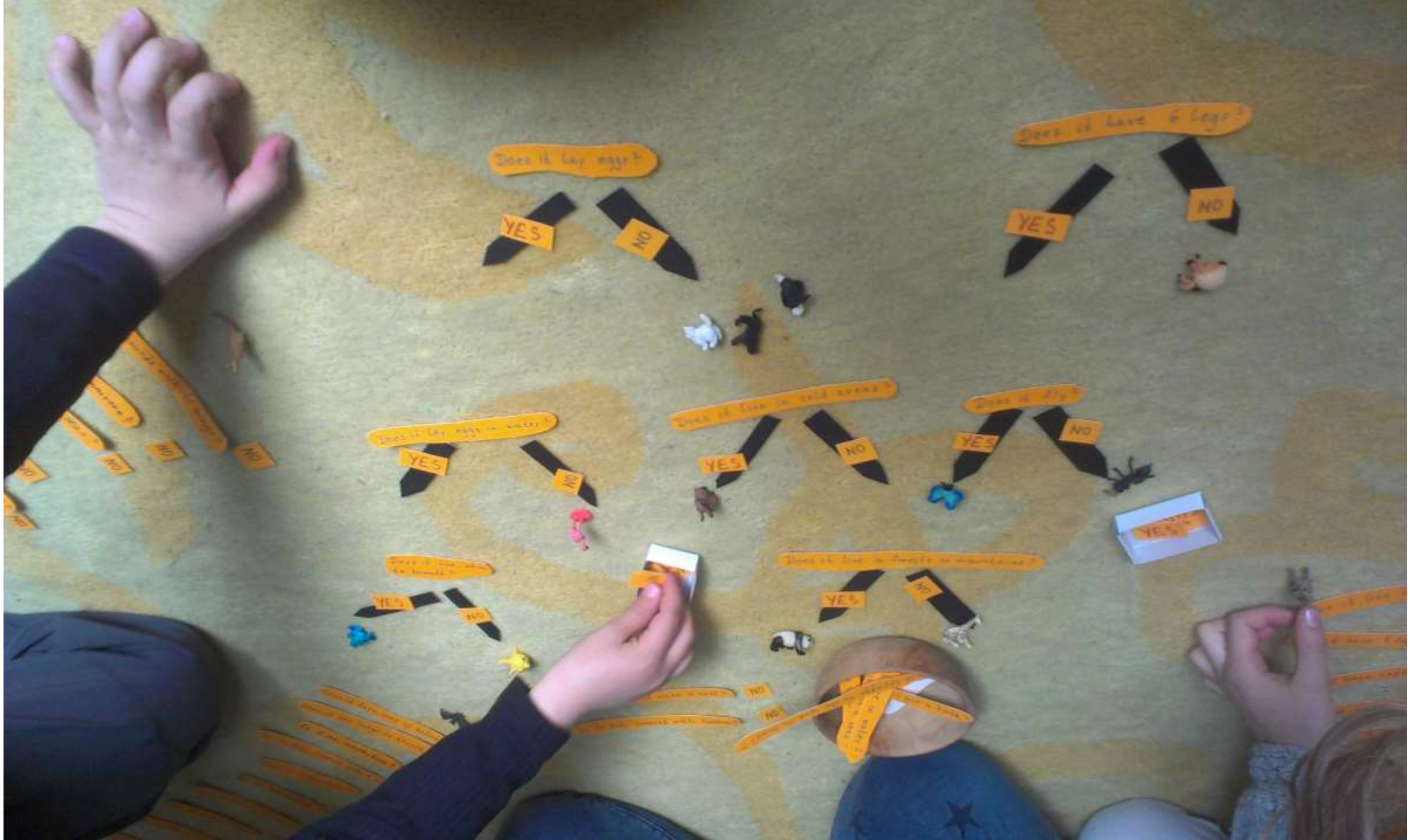
Does it lay eggs?
YES
NO
Does it have 6 legs?
YES
NO
Does it live in cold areas?
YES
NO
Does it fly
YES
NO
Does it lay eggs in water?
YES
NO
YES
Does it live in jungle or mountains?
YES
NO

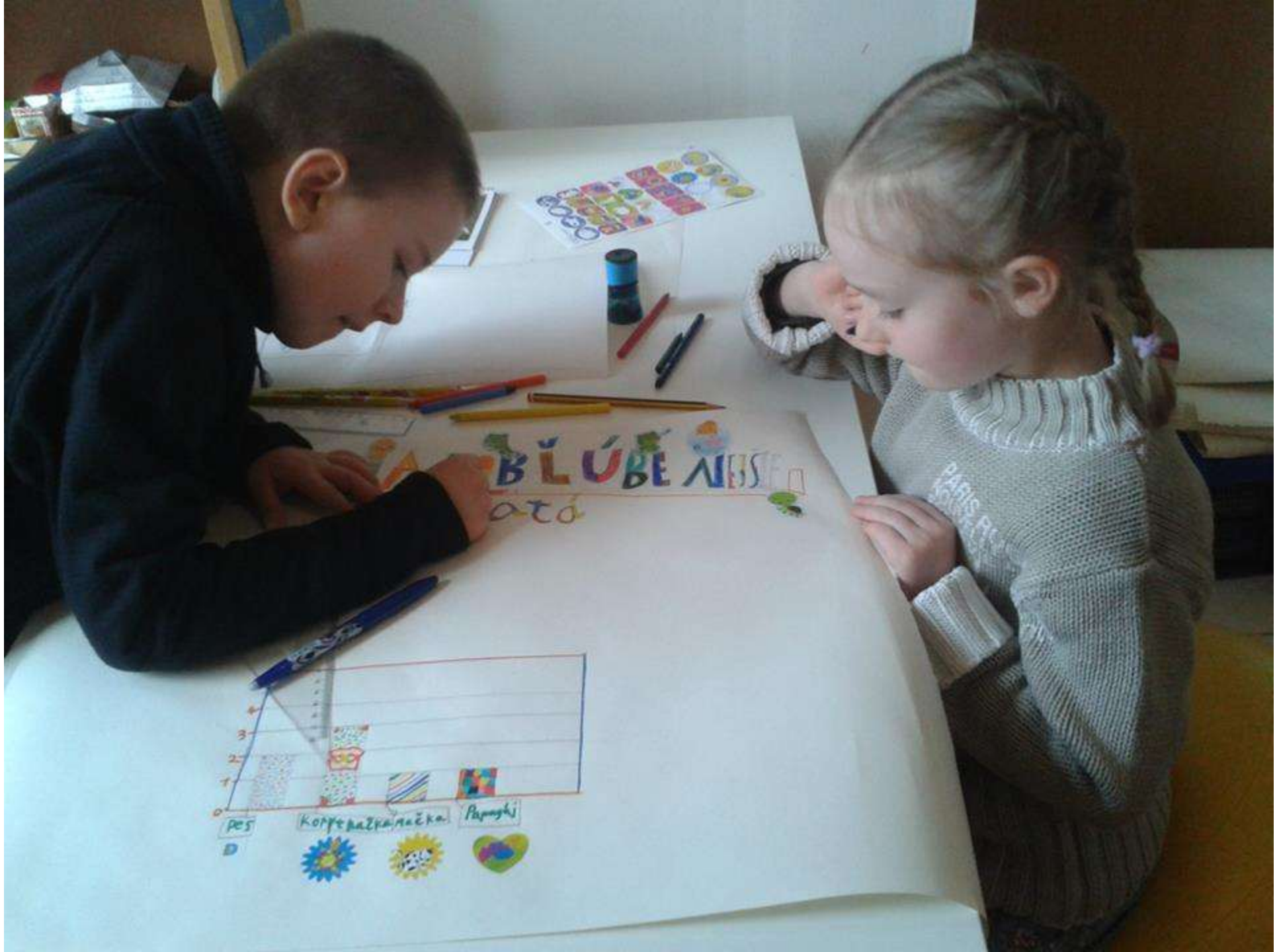
PES
Papoušek

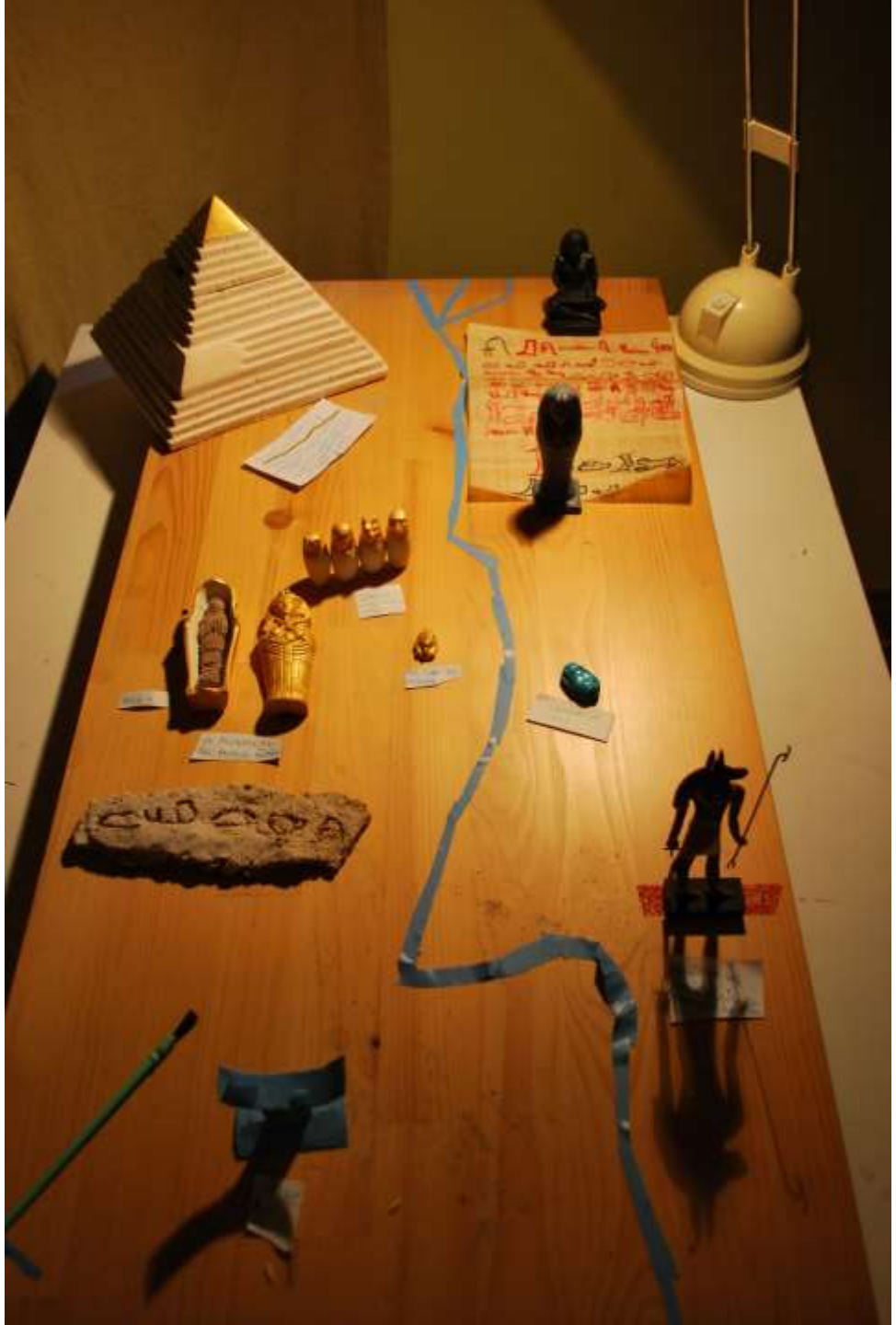

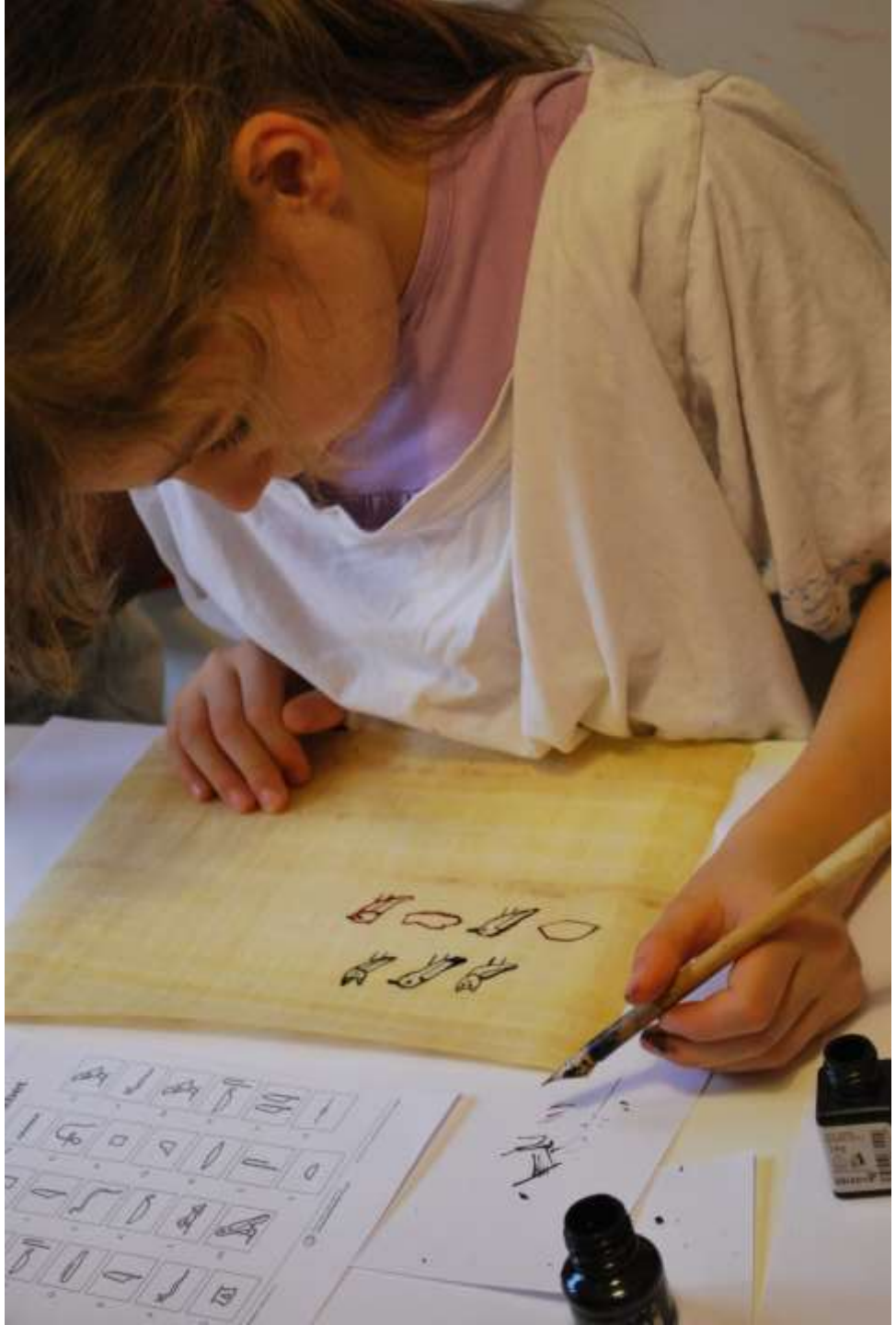

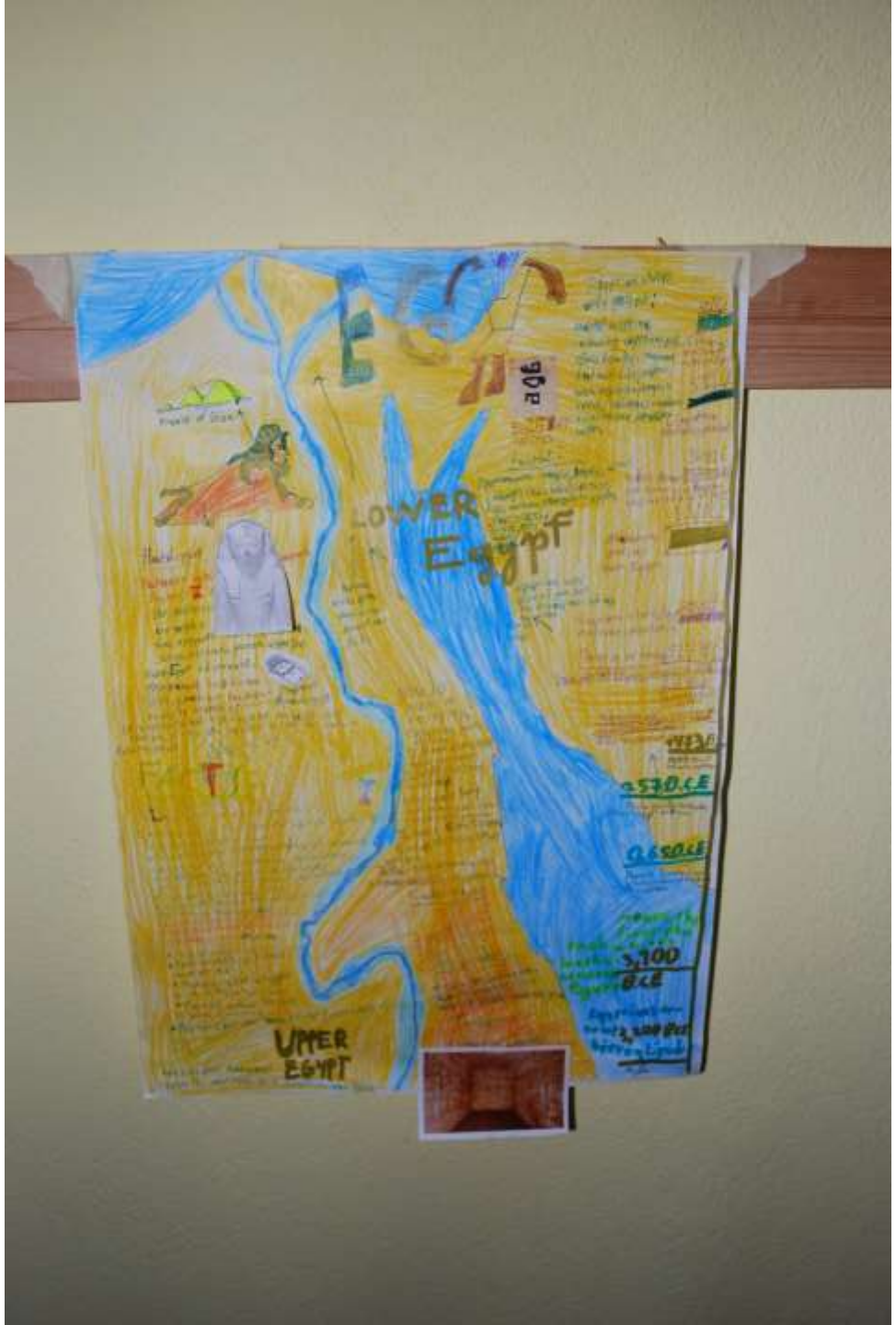
LOWER
EGYPT
UPPER
EGYPT
90B
570 CE
650 CE
>100
BCE